Name: _____

Cinco de Mayo Multiplication Arrays

Write the multiplication fact shown by each array.

example

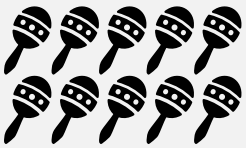

2 × 5 = 10

a.

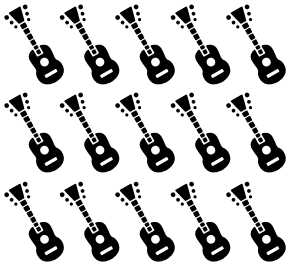

_____

b.

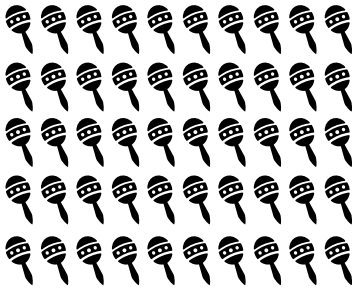

_____

c.

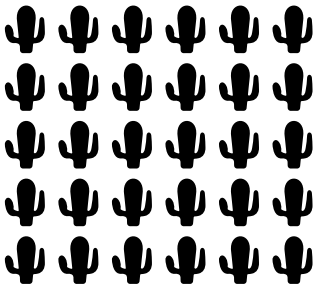

_____

d.

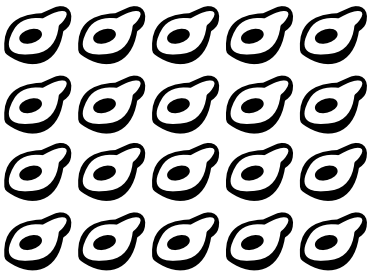

_____

e.

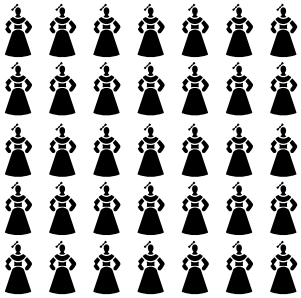

_____

f.

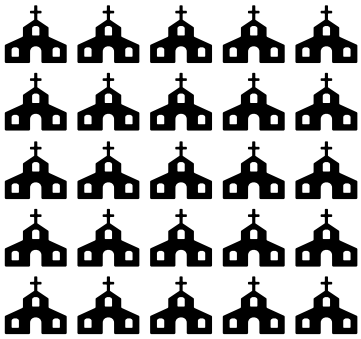

_____

g.

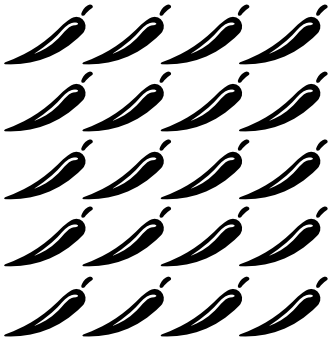

_____

h.

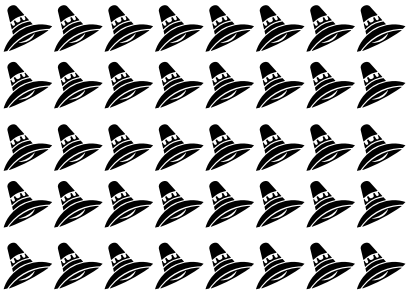

_____

i.

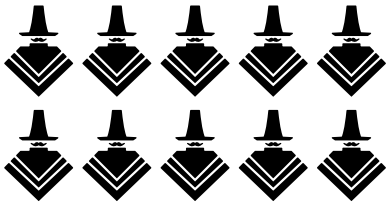

_____

j.

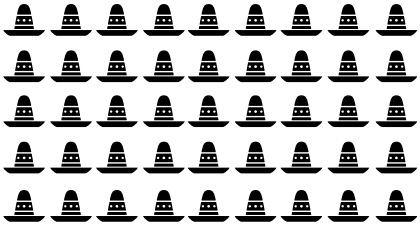

_____

k.

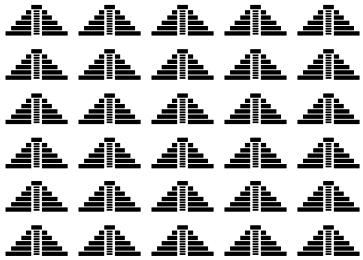

_____

ANSWER KEY

Cinco de Mayo Multiplication Arrays

Write the multiplication fact shown by each array.

example

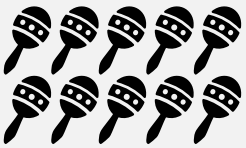

2 × 5 = 10

a.

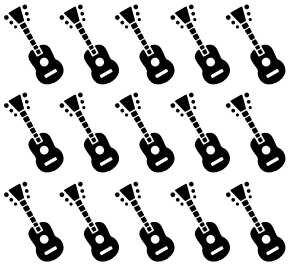

3 × 5 = 15

b.

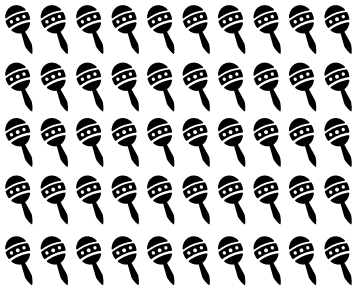

5 × 10 = 50

c.

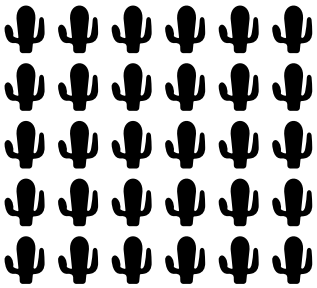

5 × 6 = 30

d.

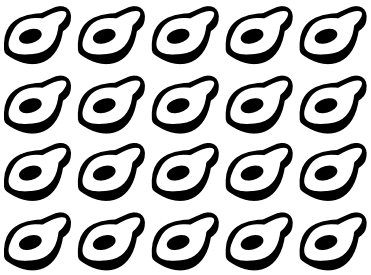

4 × 5 = 20

e.

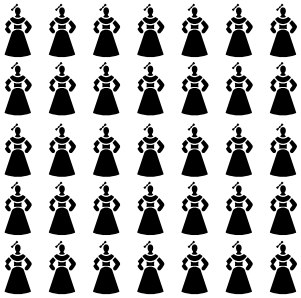

5 × 7 = 35

f.

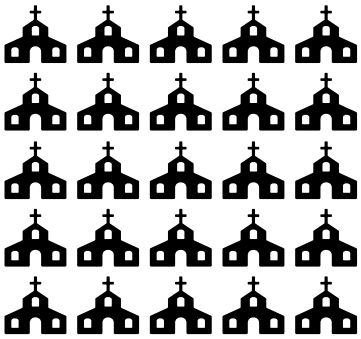

5 × 5 = 25

g.

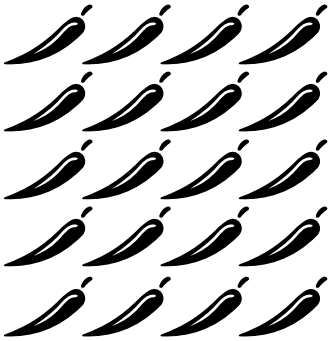

5 × 4 = 20

h.

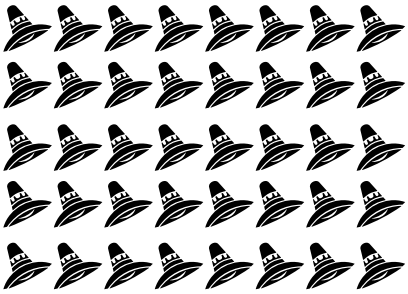

5 × 8 = 40

i.

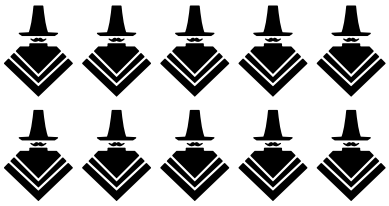

2 × 5 = 10

j.

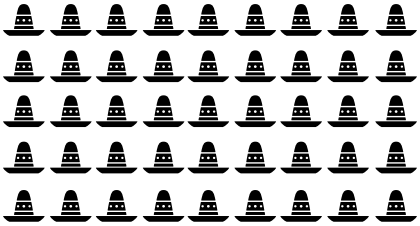

5 × 9 = 45

k.

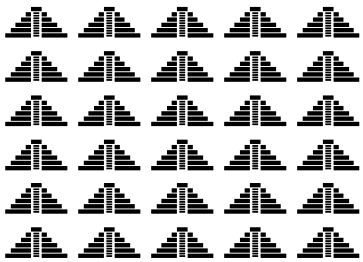

6 × 5 = 30