Name: _____

Halloween Bar Graph

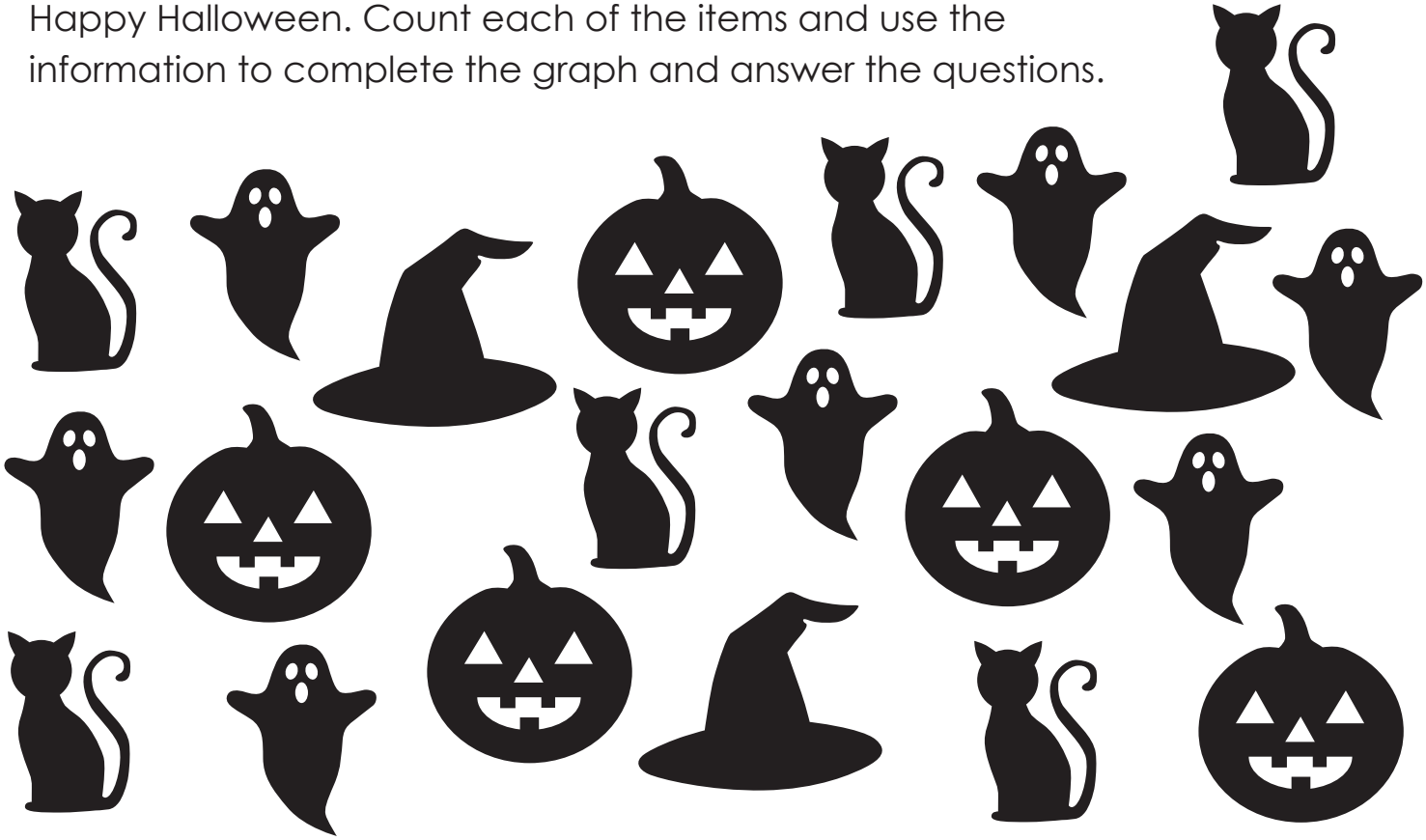

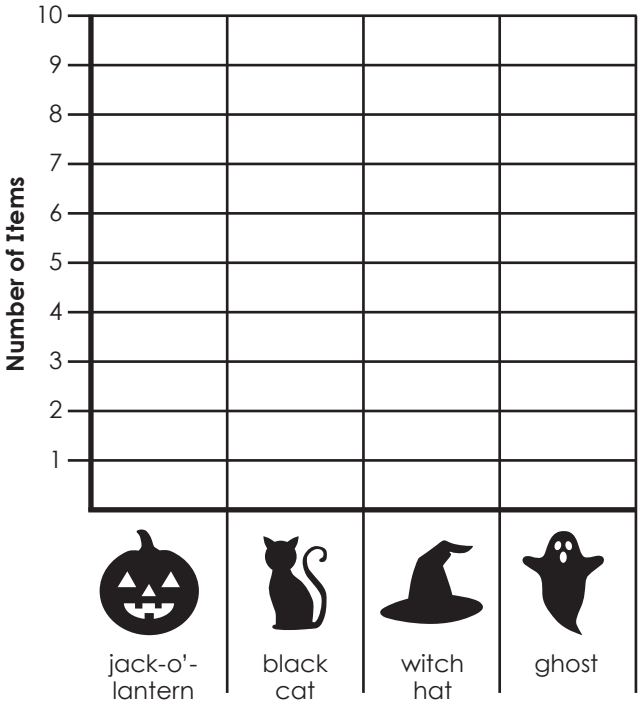

Happy Halloween. Count each of the items and use the information to complete the graph and answer the questions.

1. Which item appears the most?

_____

2. Which item appears the least?

_____

3. How many more ghosts are needed to have 10 ghosts? _____

4. How many more black cats are there than witch hats? _____

5. What is the total number of jack-o'-lanterns and black cats? _____

ANSWER KEY

Halloween Bar Graph

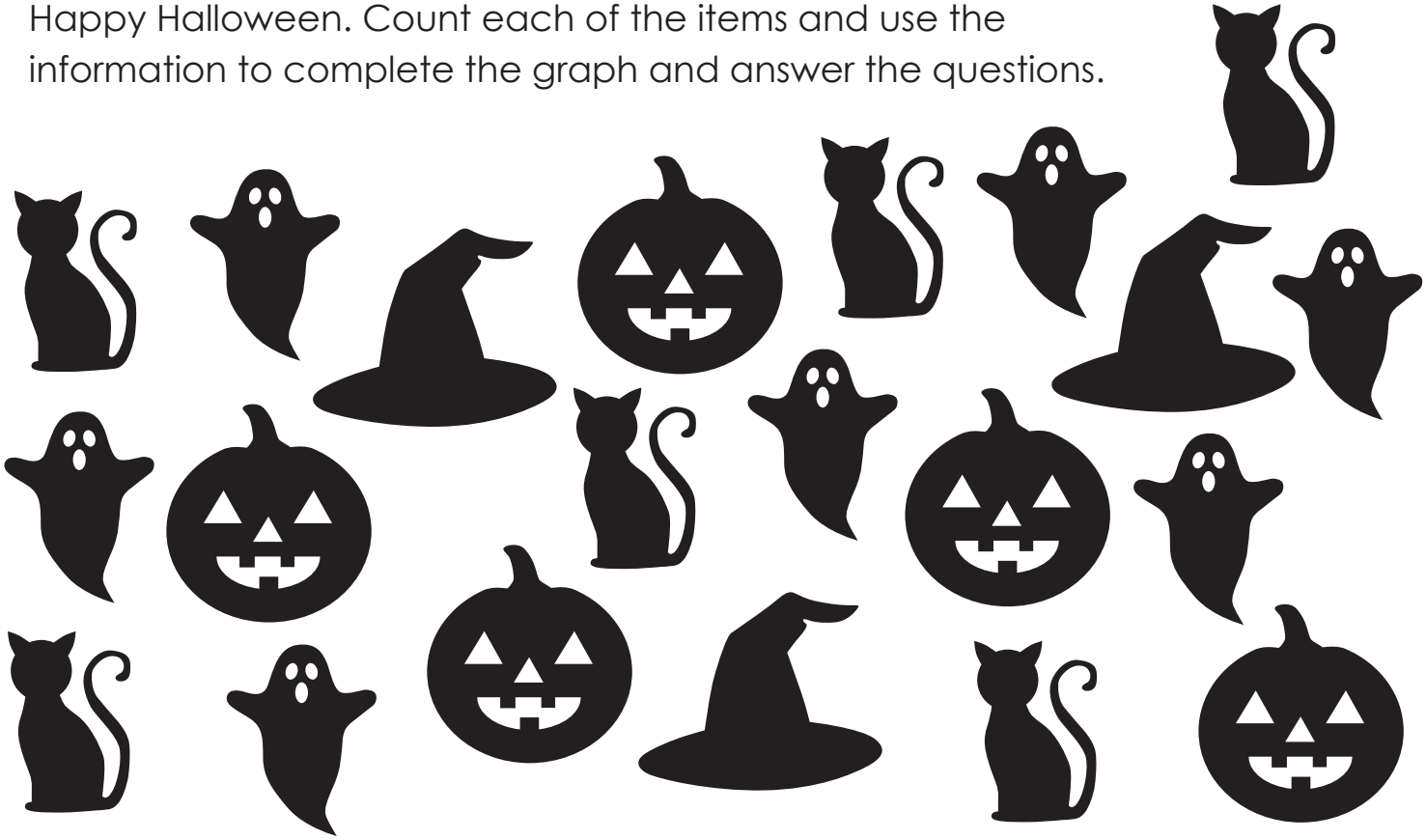

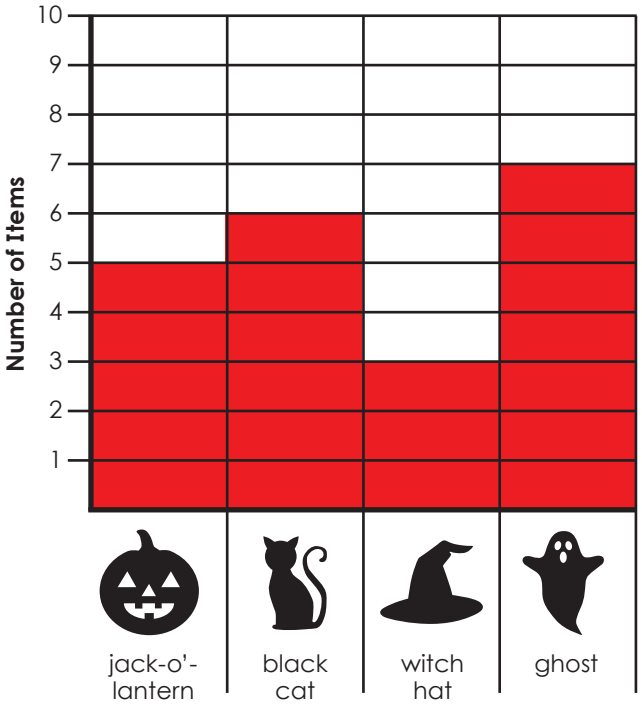

Happy Halloween. Count each of the items and use the information to complete the graph and answer the questions.

1. Which item appears the most?

ghost

2. Which item appears the least?

witch hat

3. How many more ghosts are needed to have 10 ghosts? **3**

4. How many more black cats are there than witch hats? **3**

5. What is the total number of jack-o'-lanterns and black cats? **11**