Name: _____

by 1s

Counting to 100

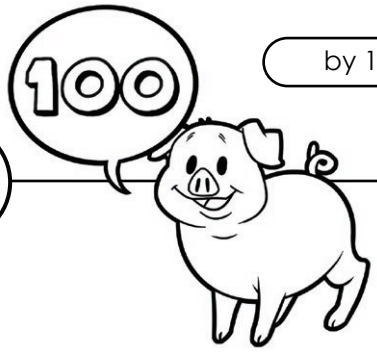

Write each missing number.

1		3		5			8		10
11			14		16		18		20
21		23		25		27			30
31			34		36				40
41				45			48		50
51			54			57			60
61				65			68		70
71		73			76				80
81			84			87			90
91				95			98		100

ANSWER KEY

by 1s

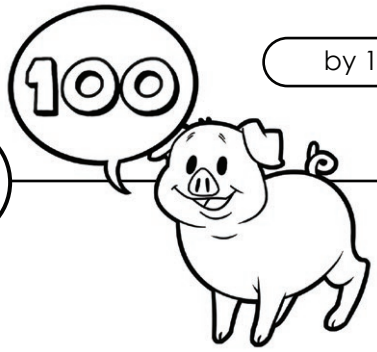

Counting to 100

Write each missing number.

1	2	3	4	5	6	7	8	9	10
11	12	13	14	15	16	17	18	19	20
21	22	23	24	25	26	27	28	29	30
31	32	33	34	35	36	37	38	39	40
41	42	43	44	45	46	47	48	49	50
51	52	53	54	55	56	57	58	59	60
61	62	63	64	65	66	67	68	69	70
71	72	73	74	75	76	77	78	79	80
81	82	83	84	85	86	87	88	89	90
91	92	93	94	95	96	97	98	99	100