Name: _____

Mystery State

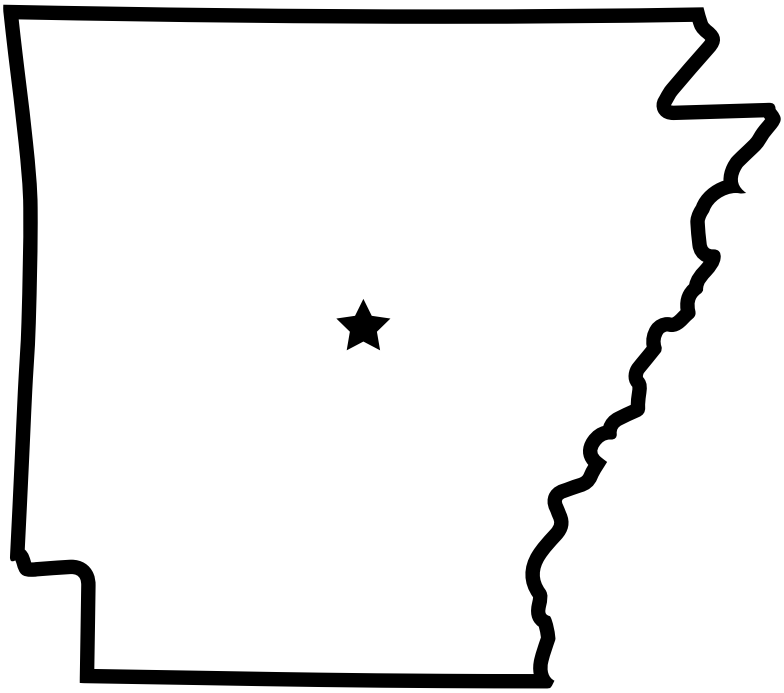

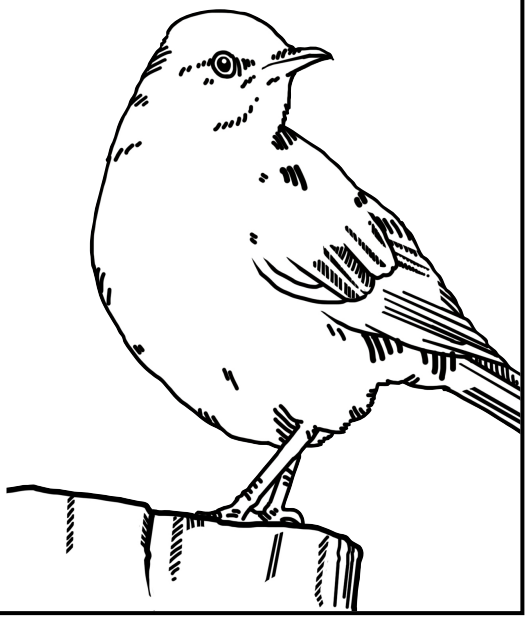

Do you know which state is shown in the picture? Use a map of the USA to help you figure out which one it is. Then complete the information at the bottom.

State Name: _____

State Capital: _____

State Nickname: _____

State Bird: _____

State Flower: _____

Bordering States: _____

_____

ANSWER KEY

Mystery State

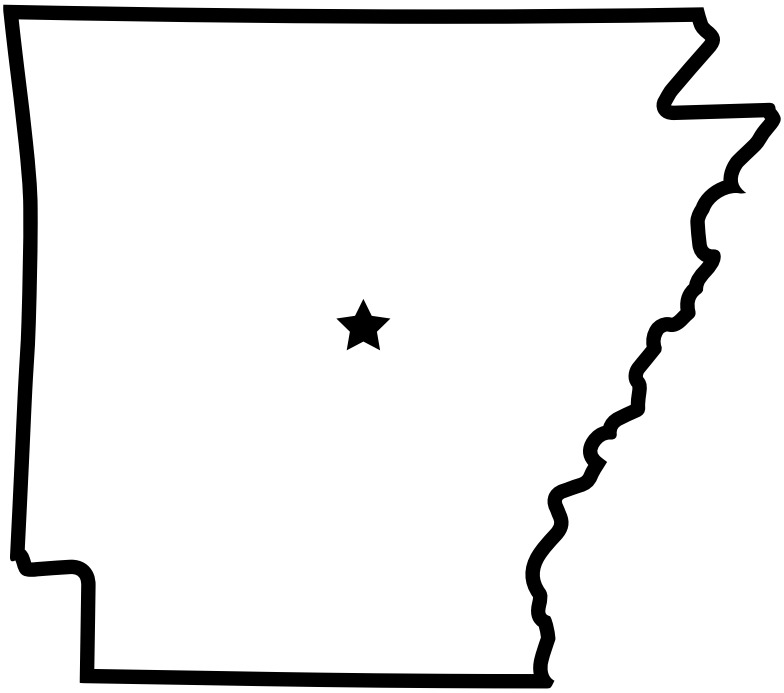

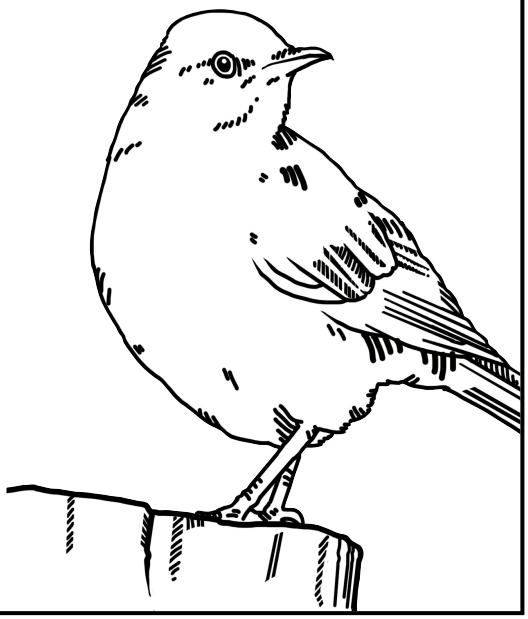

Do you know which state is shown in the picture? Use a map of the USA to help you figure out which one it is. Then complete the information at the bottom.

State Name: Arkansas

State Capital: Little Rock

State Nickname: The Natural State

State Bird: Mockingbird

State Flower: Apple Blossom

Bordering States: Missouri, Oklahoma, Texas, Louisiana, Mississippi, Tennessee