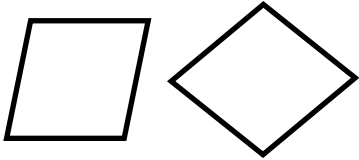


Name: _____

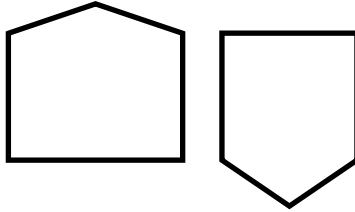
Congruent Shapes

Tell whether each pair of shapes is congruent or not congruent.

1.



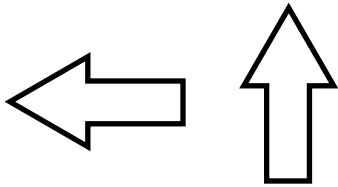
2.



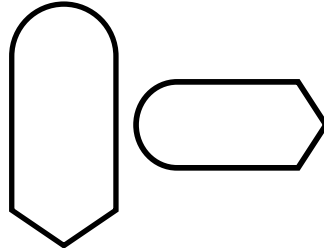
3.




4.



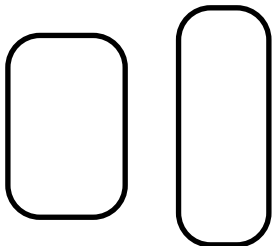
5.




6.



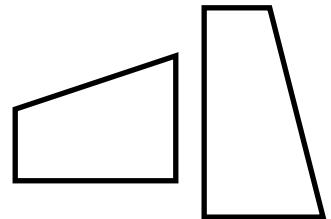
7.



8.



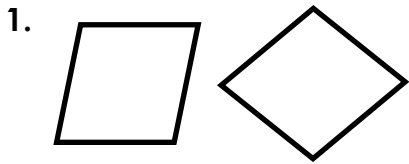
9.



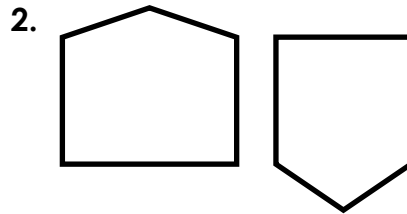
ANSWER KEY

Congruent Shapes


Tell whether each pair of shapes is congruent or not congruent.




congruent



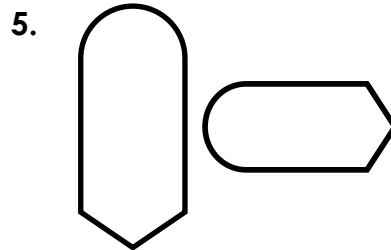
not congruent




congruent



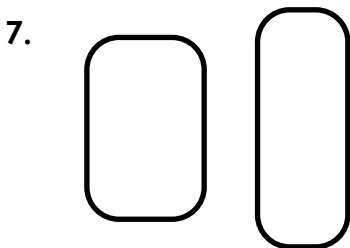
congruent




not congruent



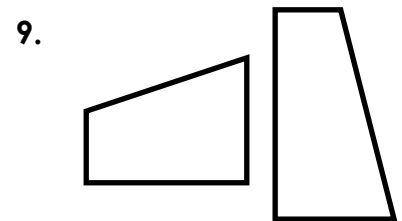
congruent



not congruent



congruent



not congruent