Name: _____

Similar & Congruent Shapes

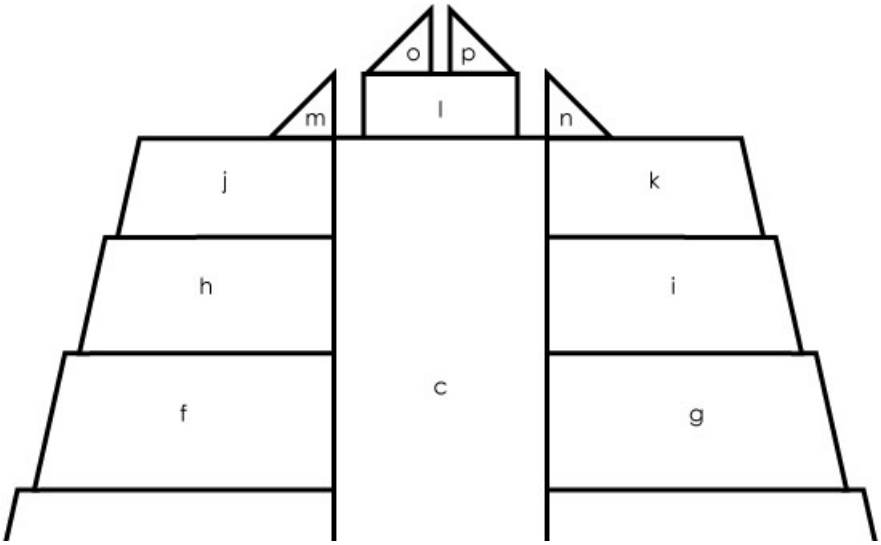

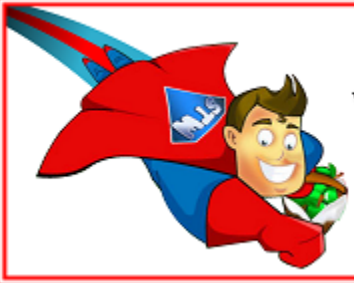

~PREVIEW~

Please log in or register to download the printable version of this worksheet.

1. Name three shapes that are similar to **c**. _____

2. Name two shapes that are congruent to **b**. _____

3. Name a shape that is congruent to **h**. _____

4. Name all the shapes that are similar to **f**. _____

5. True or False: **m**, **o**, **p**, and **n** are all congruent. _____

6. True or False: **j**, **h**, **f**, and **d** are all congruent. _____

7. True or False: All of the rectangles in the picture are congruent. _____

ANSWER KEY

Similar & Congruent Shapes

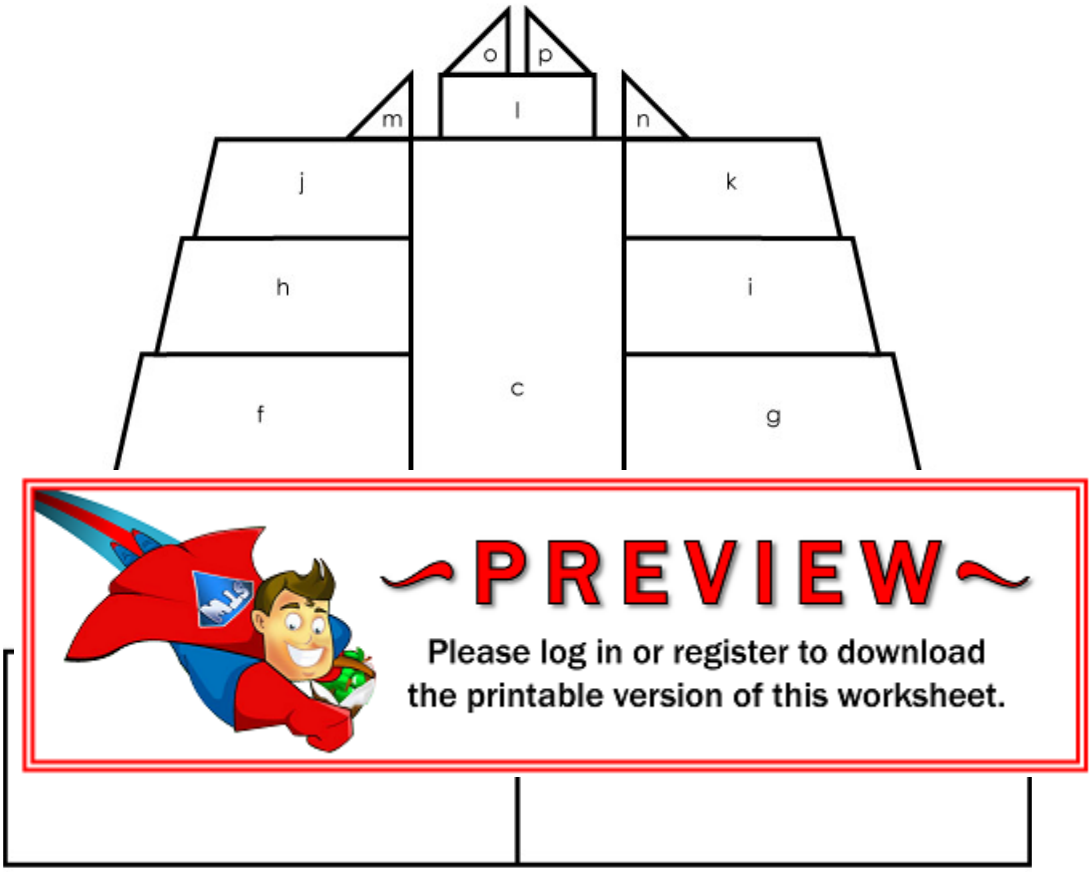

~PREVIEW~
Please log in or register to download the printable version of this worksheet.

1. Name three shapes that are similar to **c**. a, b, and l
2. Name two shapes that are congruent to **b**. a and c
3. Name a shape that is congruent to **h**. i
4. Name all the shapes that are similar to **f**. d, e, g,h, i, j, and k
5. True or False: **m**, **o**, **p**, and **n** are all congruent. true
6. True or False: **j**, **h**, **f**, and **d** are all congruent. false
7. True or False: All of the rectangles in the picture are congruent. false

Similar & Congruent Shapes

Key

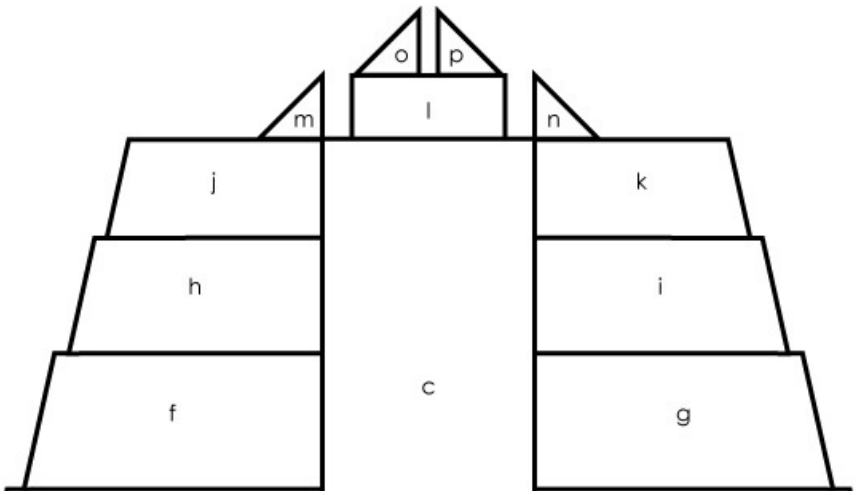

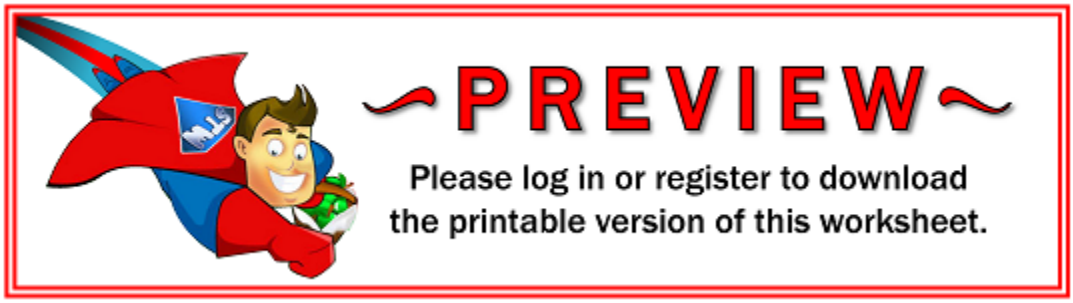

Rectangles a, b, and c are congruent.
Rectangles a, b, c, and l are similar.
Quadralaterals d and e are congruent.
Quadralaterals f and g are congruent.
Quadralaterals h and i are congruent.
Quadralaterals j and k are congruent.
Quadralaterals d, e, f, g, h, i, j, and k are similar.
Triangles m, n, o, and p are all congruent.