Name:_____

Count by 5s

Count by 5s and fill in the missing numbers in each group of penguins.

a.

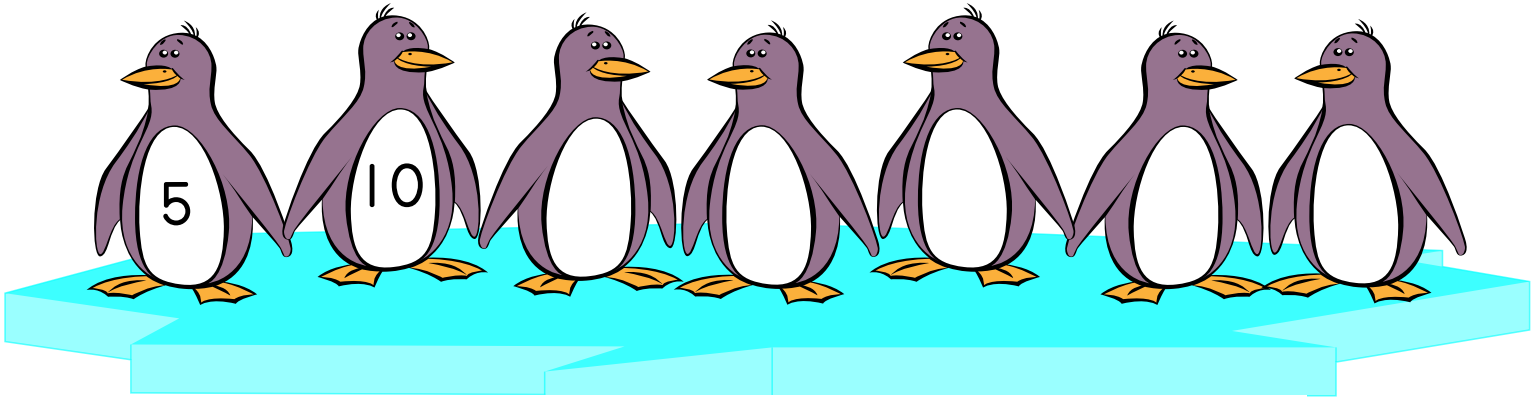

b.

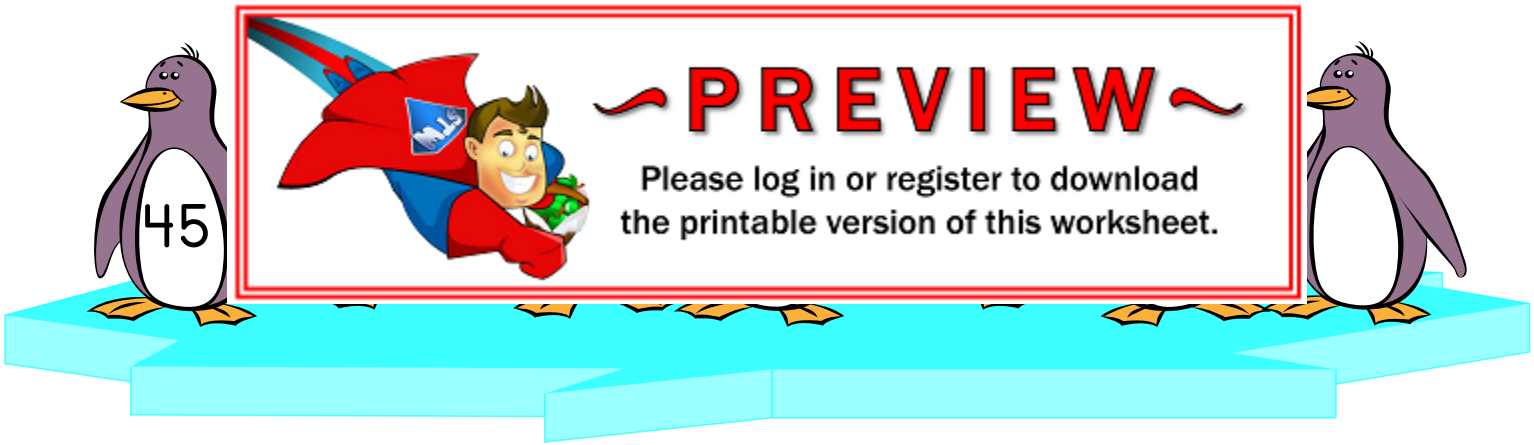

~PREVIEW~
Please log in or register to download the printable version of this worksheet.

c.

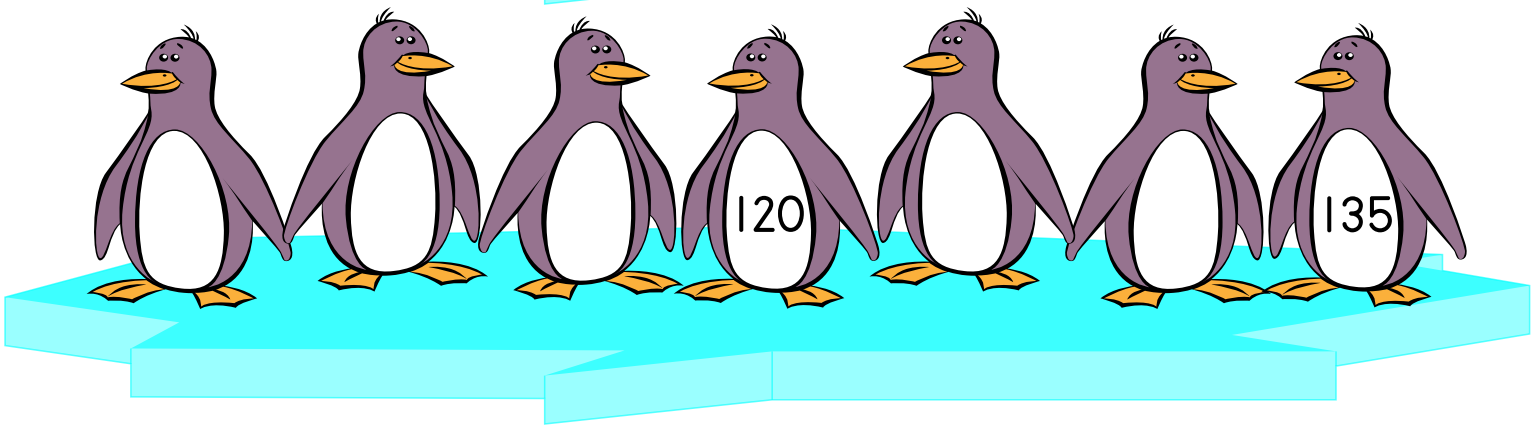

ANSWER KEY

Count by 5s

Count by 5s and fill in the missing numbers in each group of penguins.

a.

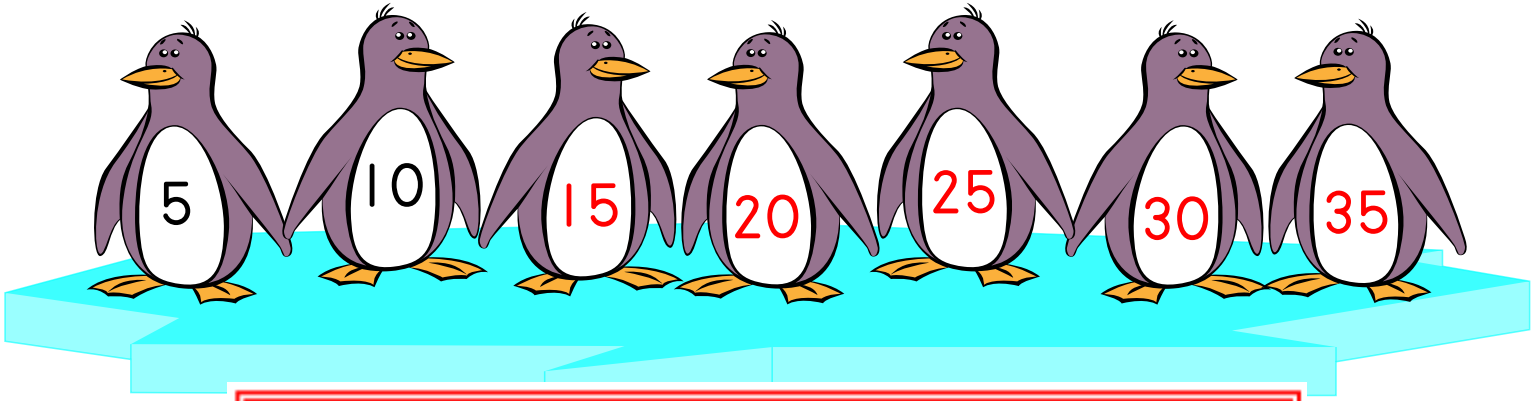

b.

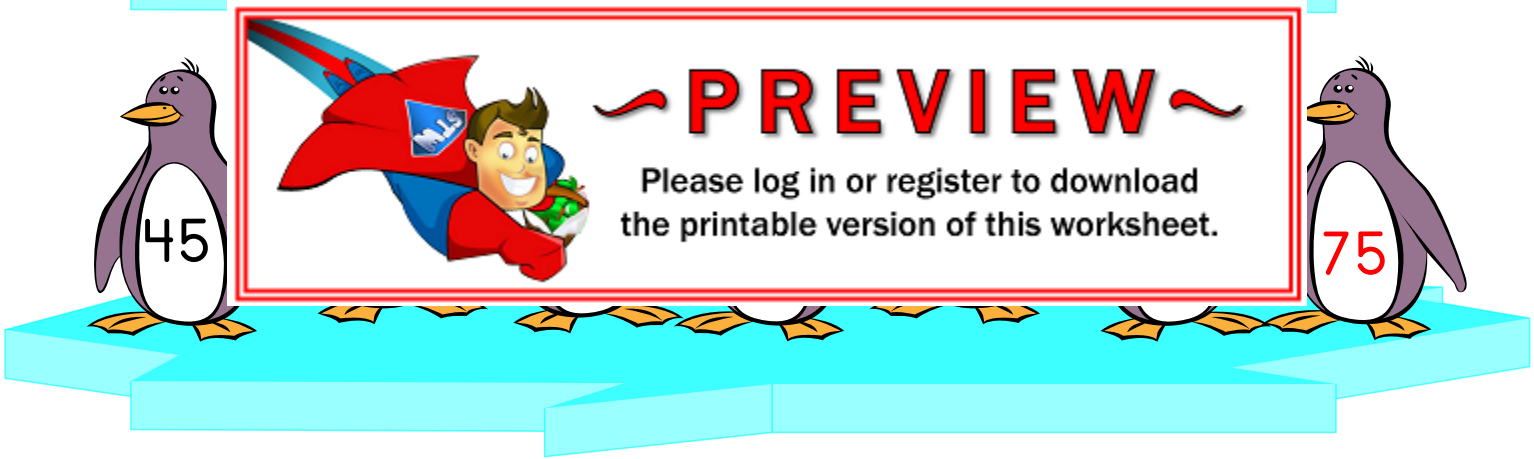

~PREVIEW~
Please log in or register to download the printable version of this worksheet.

c.

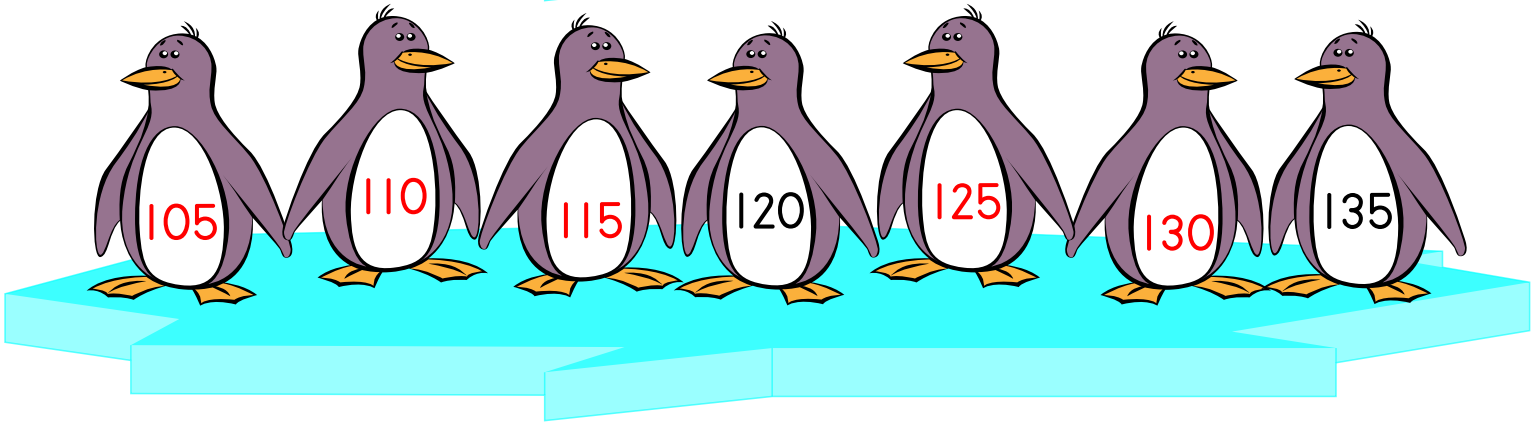