Name: _____

Counting by 5s

a.

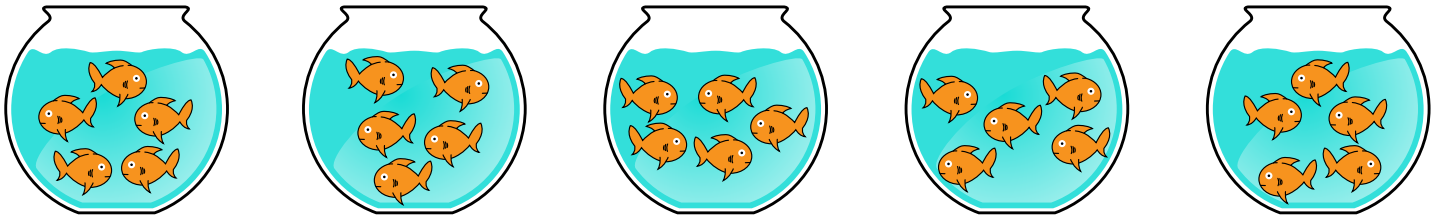

Find the total number of fish by counting by 5s.

5 10

_____ _____ _____ _____ _____

b. Find the total number of flowers by counting by 5s.

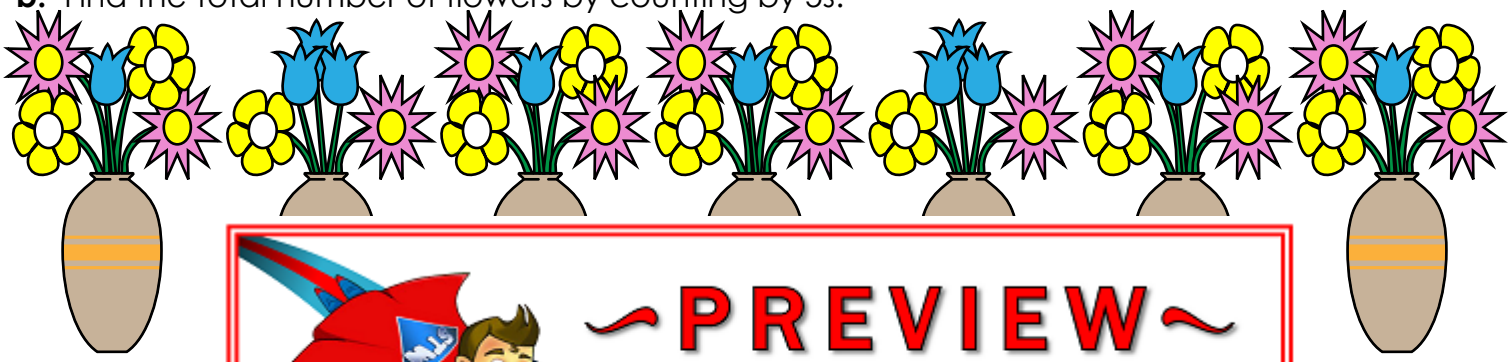

_____ _____

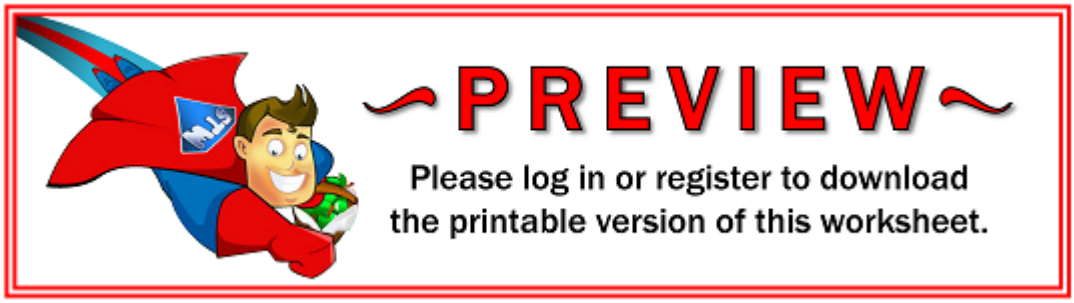

c.

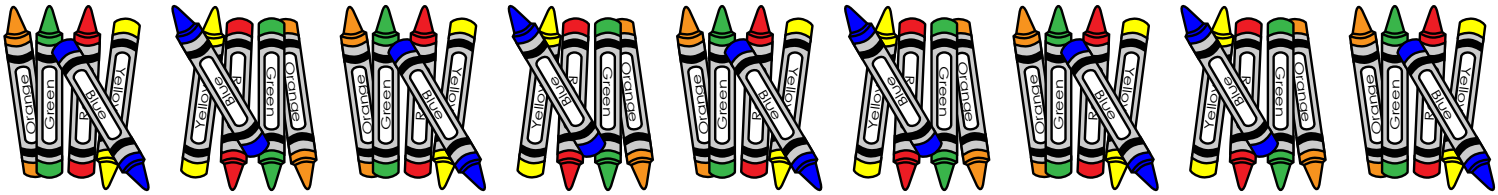

Find the total number of crayons by counting by 5s.

_____ _____ _____ _____ _____ _____ _____ _____ _____

d.

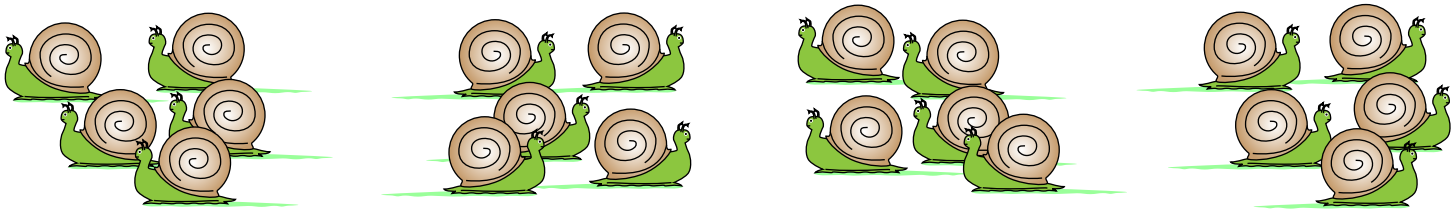

Find the total number of snails by counting by 5s.

_____ _____ _____ _____

ANSWER KEY

Counting by 5s

a.

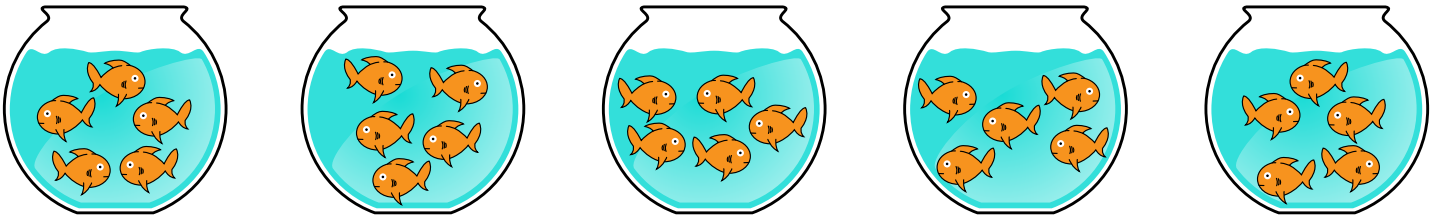

Find the total number of fish by counting by 5s.

5 10 15 20 25

b. Find the total number of flowers by counting by 5s.

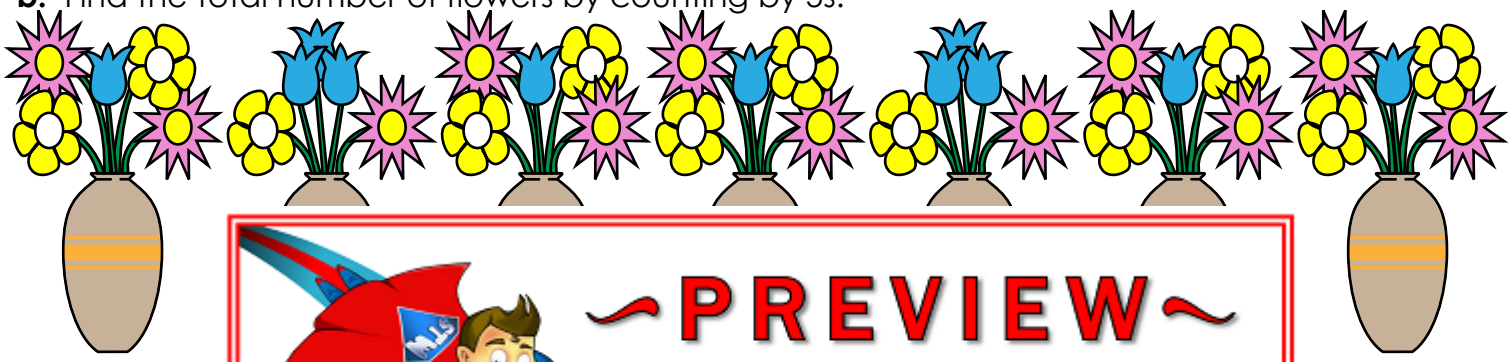

5 35

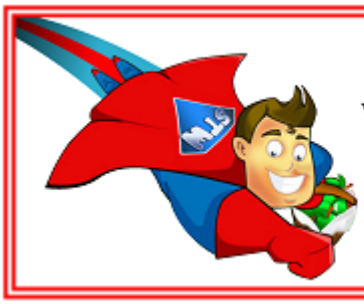

~PREVIEW~

Please log in or register to download the printable version of this worksheet.

c.

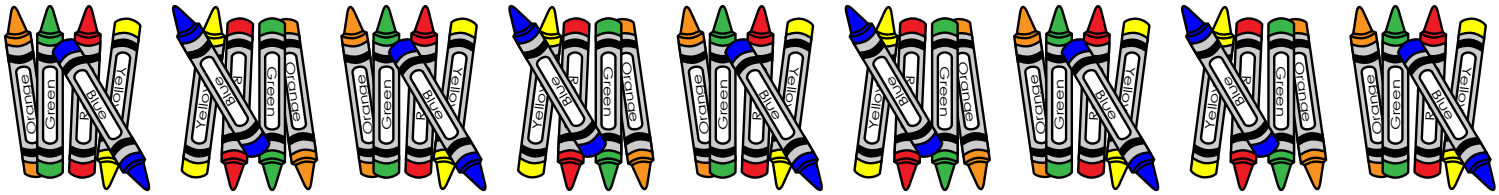

Find the total number of crayons by counting by 5s.

5 10 15 20 25 30 35 40 45

d.

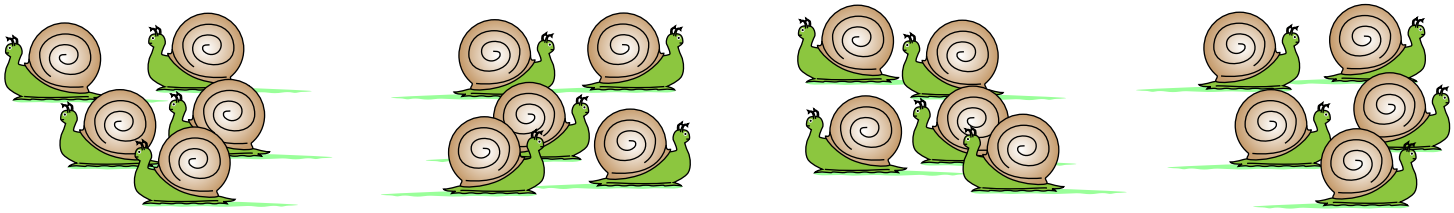

Find the total number of snails by counting by 5s.

5 10 15 20