Name: _____

Area of a Rectangle

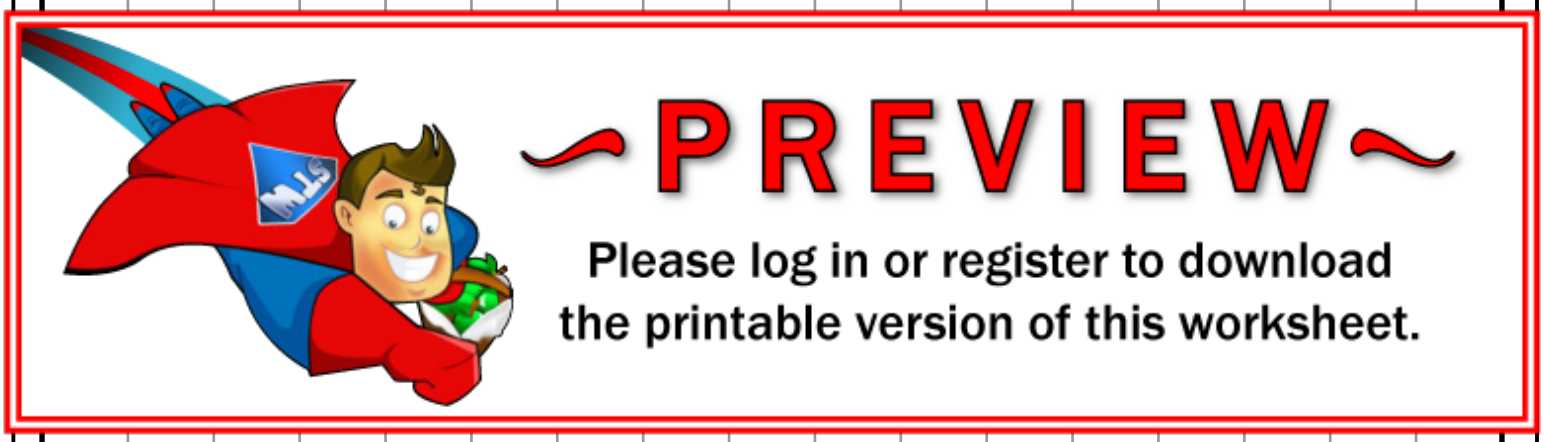

On the grid below, draw a quadrilateral that has an area of 20 square units.

ANSWER KEY

Area of a Rectangle

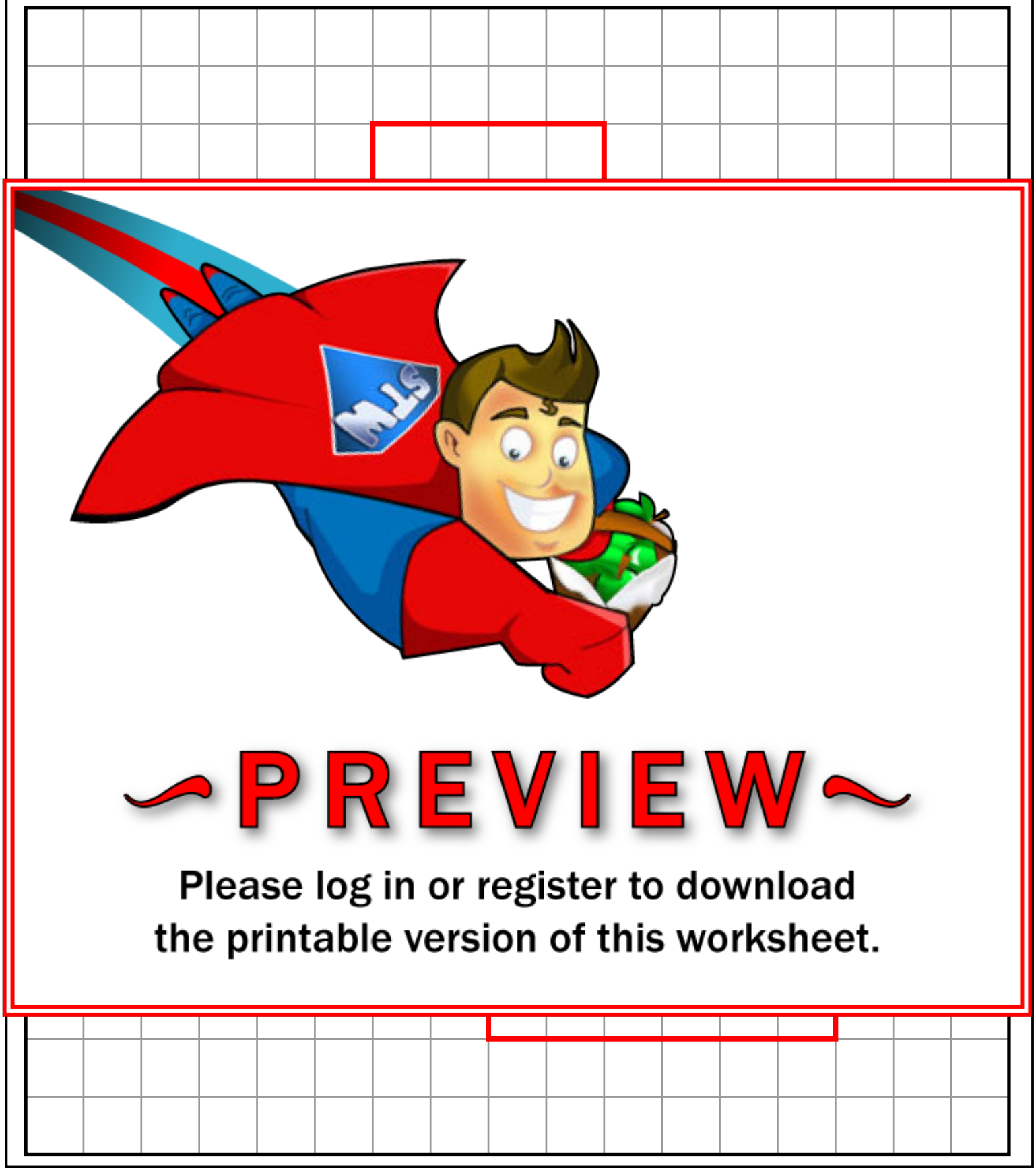

On the grid below, draw a quadrilateral that has an area of 20 square units.

PREVIEW

Please log in or register to download the printable version of this worksheet.