Name: _____

K-36 Subtraction within 5

Daily Word Problem

Tess has 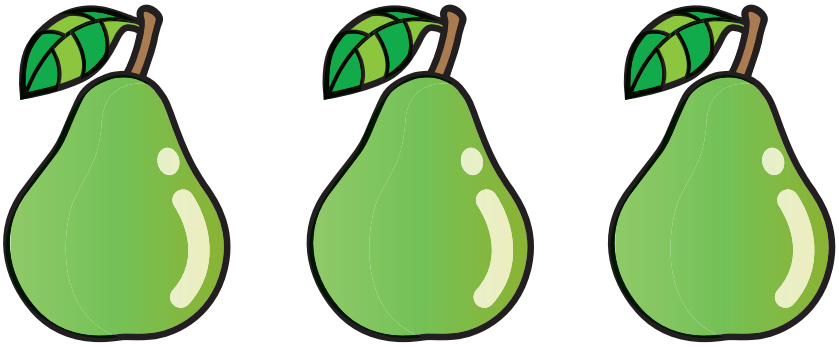 .

She ate 1.

How many 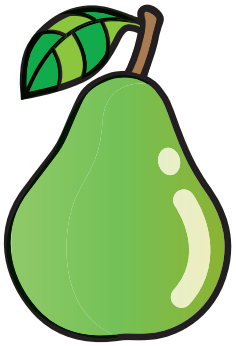 s does Tess have left? _____

_____ – _____ = _____

Name: _____

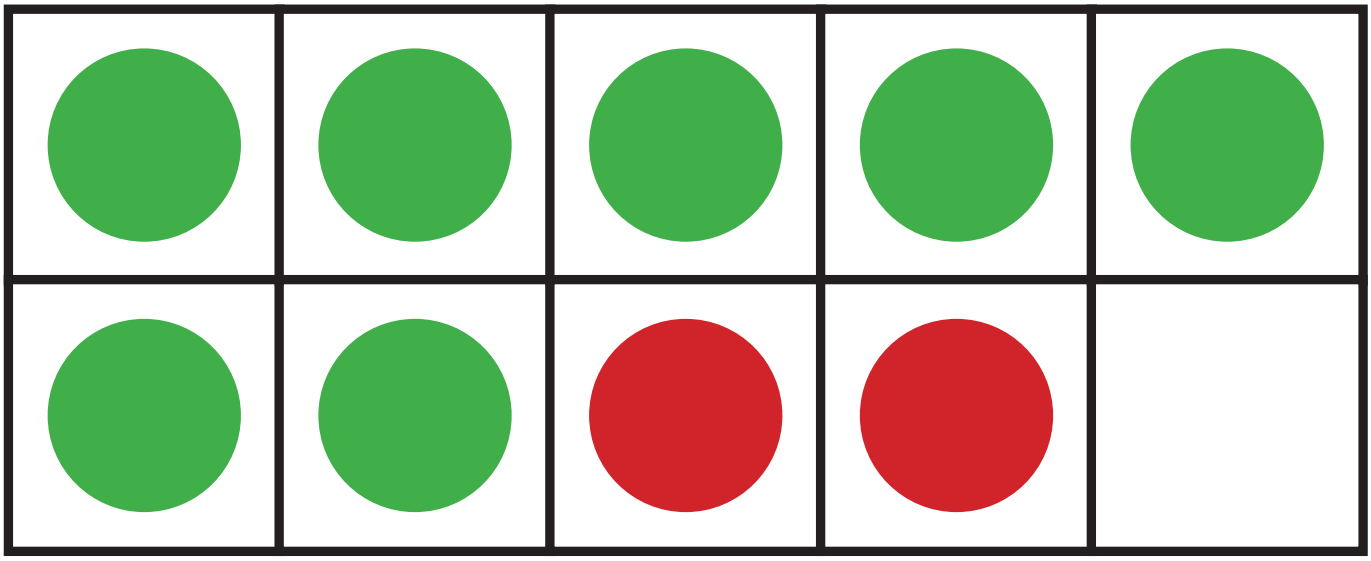

K-37 Addition to 10

Daily Word Problem

How many ◯s are there? _____

_____ + _____ = _____

Name: _____

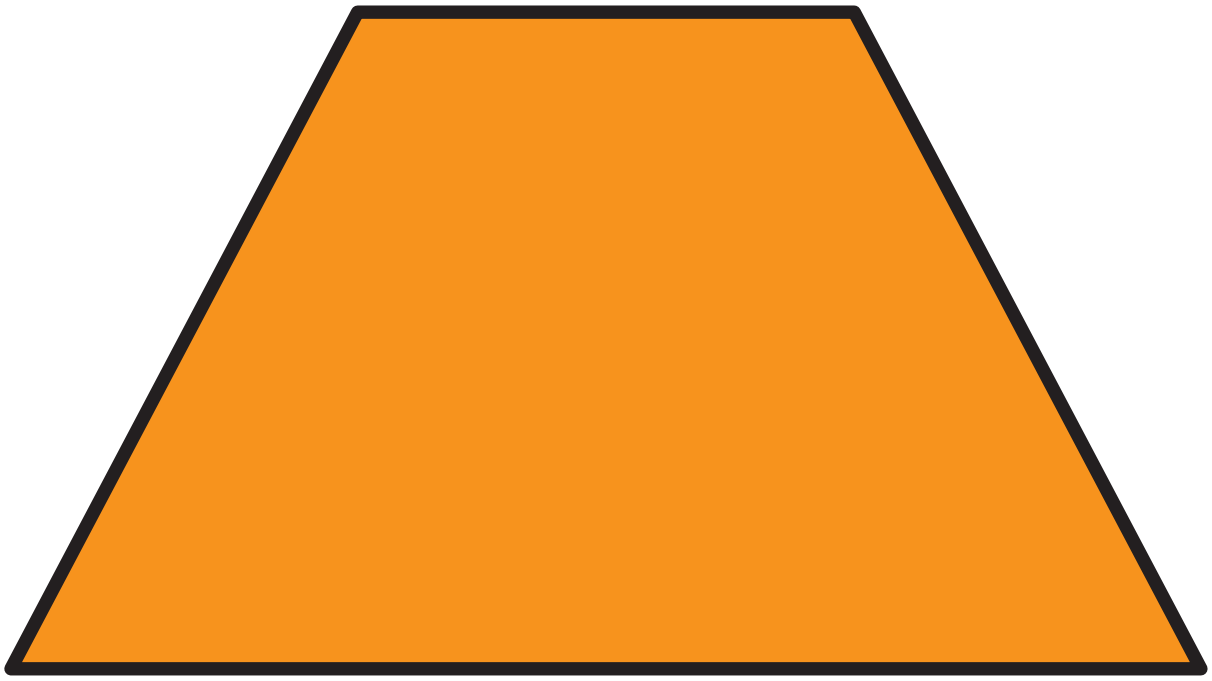

K-38 Identifying Basic Shapes

Daily Word Problem

How many sides does this shape have? _____

What shape is this? _____

Name: _____

K-39 Subtraction within 5

Daily Word Problem

You have 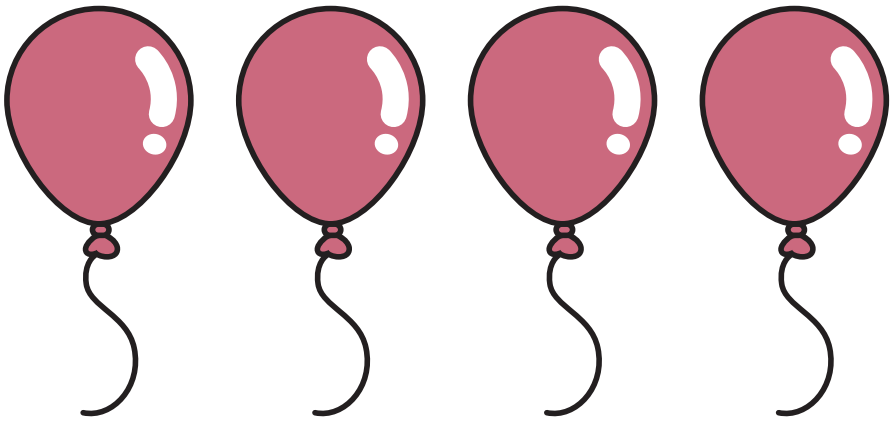 .

2 of them pop.

How many 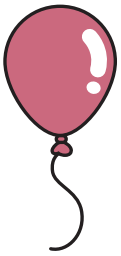 s

do you have left? _____

_____ – _____ = _____

Name: _____

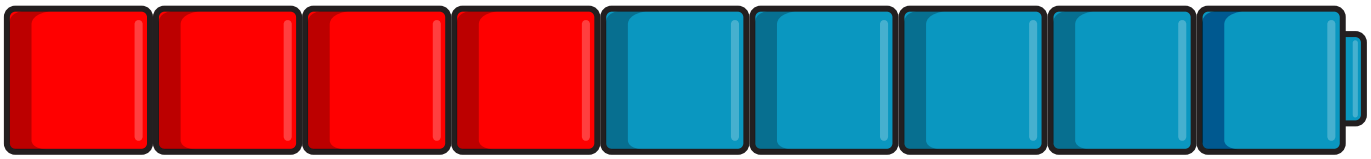

K-40 Addition to 10

Daily Word Problem

How many cubes are there in all? _____

_____ + _____ = _____