Name: _____

Daily Math Practice

C

086

Math Buzz

Multiply.

2 x 6 = _____

Find the product of 6 and 5.

_____

$$\begin{array}{r} 6 \\ \times\ 3 \\ \hline \end{array}$$

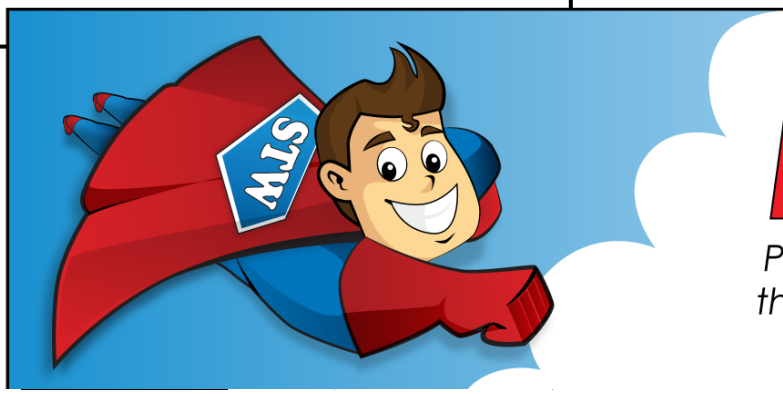

Angel put 8 stuffed animals in rows in his playroom. There are 4 animals in each row. Which equation could be used to represent this situation?

(a.) **8 x 4 = ____**

(c.) **8 + 4 = ____**

(b.) **____ ÷ 4 = 8**

(d.) **____ x 4 = 8**

Preview

Please log in to download the printable version of this worksheet.

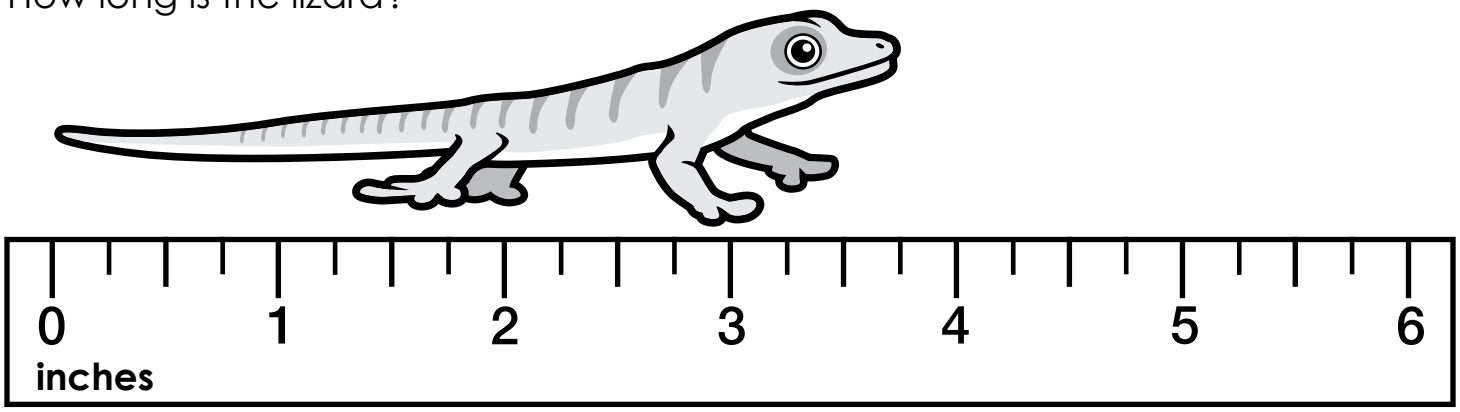

How long is the lizard?

$3\frac{3}{4}$ inches **$4\frac{1}{4}$ inches** **$3\frac{1}{2}$ inches** **$2\frac{3}{4}$ inches**

Name: _____

Daily Math Practice

C

087

Math Buzz

Multiply.

7 x 3 = _____

Find the product of 4 and 7.

_____

7

Draw a line to match each angle.

right angle

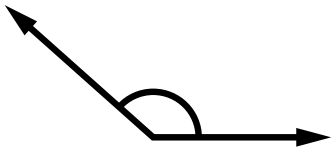

less than a right angle

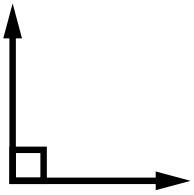

more than a

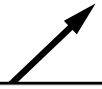

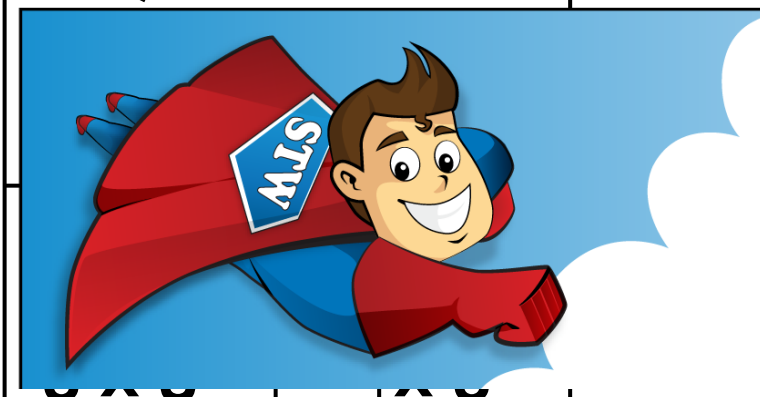

Preview

Please log in to download the printable version of this worksheet.

answer: _____

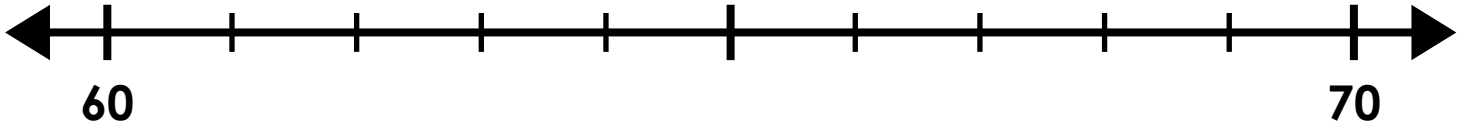

Round to the **nearest ten** using the number line.

Label **66** on the number line.

Which is closer to 66? **60** or **70**

66 rounded to the nearest ten is _____.

Name: _____

Math Buzz

Daily Math Practice

C

088

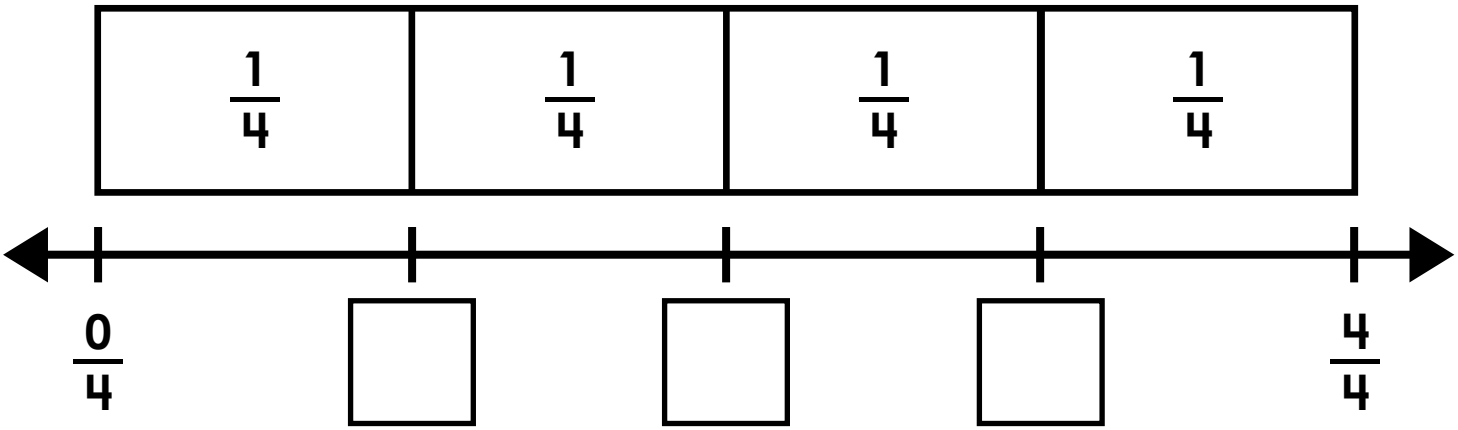

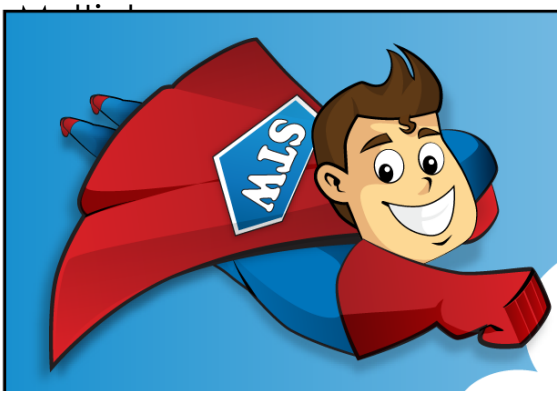

Label the fractions on the number line.

Preview

Please log in to download the printable version of this worksheet.

$$\begin{array}{r} 8 \\ \times\ 4 \\ \hline \end{array}$$

Circle the multiples of 8.

18	64	80	24
56	42	48	90
70	40	32	72

Fill in the missing numbers.

$\square - 2{,}556 = 3{,}070$

$8{,}771 - \square = 4{,}939$

Name: _____

Daily Math Practice

C

089

Math Buzz

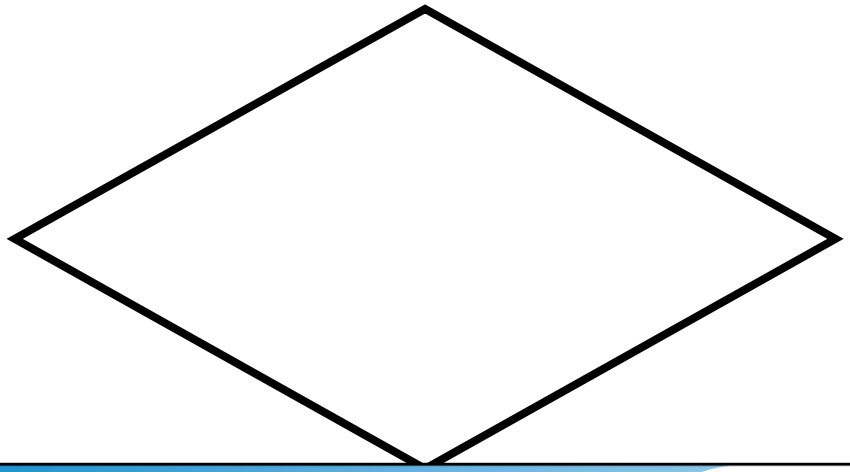

Draw two lines to divide the quadrilateral into four equal triangles.

Multiply.

3 x 9 = _____

Find the product of 9 and 5.

_____

9

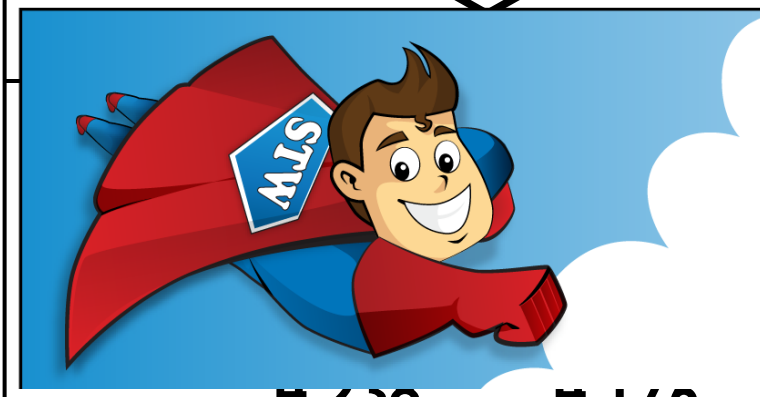

Preview

Please log in to download the printable version of this worksheet.

4,238 **4,178**

Harper and Avery went to Tia's Taco Truck for lunch. Harper ordered a salad and guacamole. Avery ordered 3 tacos and chips & salsa. How much more did Avery's lunch cost?

answer: _____

Tia's Taco Truck

Taco	$4
Burrito	$10
Salad	$9
Chips & Salsa	$5
Guacamole	$3

Name: _____

Daily Math Practice

C

090

Math Buzz

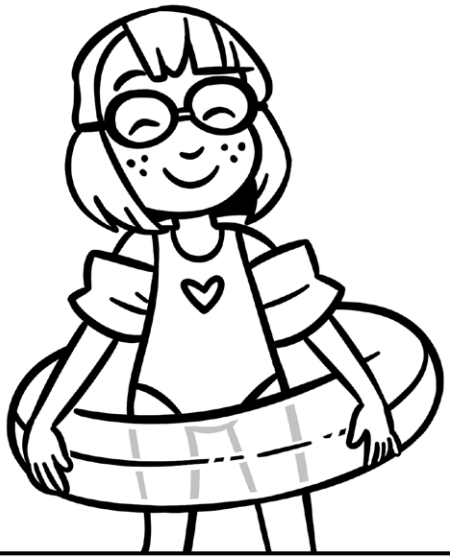

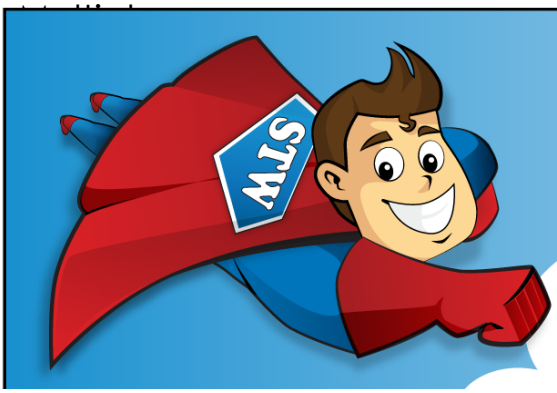

On Saturday 184 people swam at Saxon Woods Pool.
On Sunday, 197 people swam.

How many people swam over the weekend in all? _____

Round the total to the nearest hundred. _____

Preview

Please log in to download the printable version of this worksheet.

_____

10
x 2

6 cm

Perimeter = _____ **cm**

Circle the multiples of 9.

81	**27**	**40**	**52**
16	**32**	**63**	**54**
12	**36**	**72**	**46**

Solve.

(586 + 261) + 966 = _____

519 + (168 + 348) = _____

Math Buzz ANSWERS

Daily Math Practice C 086-090

Multiply.

2 x 6 = 12

Find the product of 6 and 5.

30

6
x 3
18

Angel put 8 stuffed animals in rows in his playroom. There are 4 animals in each row. Which equation could be used to represent this situation?

a. 8 x 4 = ____
b. ____ ÷ 4 = 8
c. 8 + 4 = ____
d. ____ x 4 = 8

Solve.

7,389 + 784 = 8,173

2,245 = 9,134 – 6,889

Circle the multiples of 7.

21 70 32 52
80 49 42 36
63 81 56 28

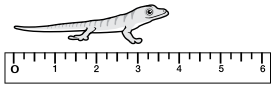

How long is the lizard?

$3\frac{3}{4}$ inches $4\frac{1}{4}$ inches
$3\frac{1}{2}$ inches $2\frac{3}{4}$ inches

Multiply.

7 x 3 = 21

Find the product of 4 and 7.

28

7
x 5

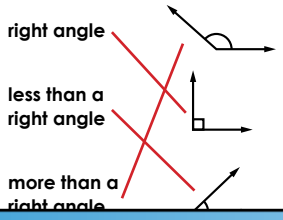

Draw a line to match each angle.

Jazleen has an art box with 8 equal sections. She put crayons in 7 of the sections. In what fraction of the art box did Jazleen put crayons?

7

Fill in the missing number.

3 x 8 = 8 x 3

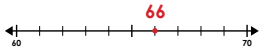

Round to the **nearest ten** using the number line.

Label **66** on the number line.

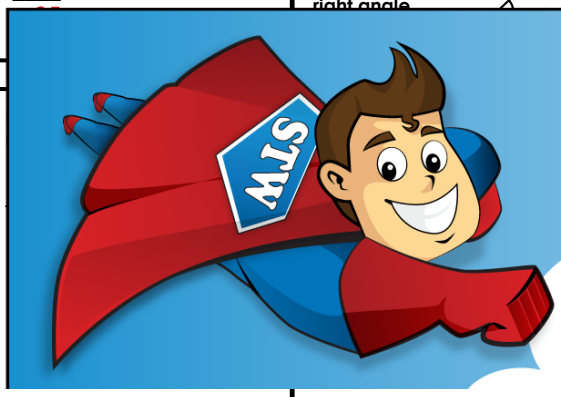

Which is closer to 66?

60 or 70

66 rounded to the

Preview

Please log in to download the printable version of this worksheet.

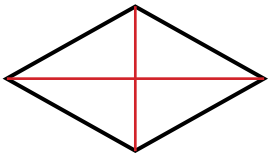

Draw two lines to divide the quadrilateral into four equal triangles.

Multiply.

3 x 9 = 27

Find the product of 9 and 5.

45

9
x 4
36

Circle the number that does **not** round to 4,200.

4,182 4,213 4,107
4,238 4,176

Fill in the missing number.

4 x 5 = 5 x 4

Harper and Avery went to Tia's Taco Truck for lunch. Harper ordered a salad and guacamole. Avery ordered 3 tacos and chips & salsa. How much more did Avery's lunch cost?

Harper: $9 + $3 = $12
Avery: 3 x $4 = $12,
$12 + $5 = $17
$17 – $12 = 5

answer: $5

On Saturday 184 people swam at Saxon Woods Pool. On Sunday, 197 people swam.

How many people swam over the weekend in all?

381

Round the total to the nearest hundred.

400

Multiply.

5 x 10 = 50

Find the product of 10 and 6.

60

10
x 2
20

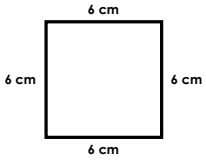

Find the perimeter of the square.

6 + 6 + 6 + 6 = 24

Perimeter = 24 cm

Solve.

(586 + 261) + 966 = 1,813

847 + 966 = 1,813

519 + (168 + 348) = 1,035

519 + 516 = 1,035

Circle the multiples of 9.

81 27 40 52
16 32 63 54
12 36 72 46