Name(s): _____

Penguin Sum Game

Skills Overview

- Students will practice finding pairs of numbers that add up to 11.

Example:

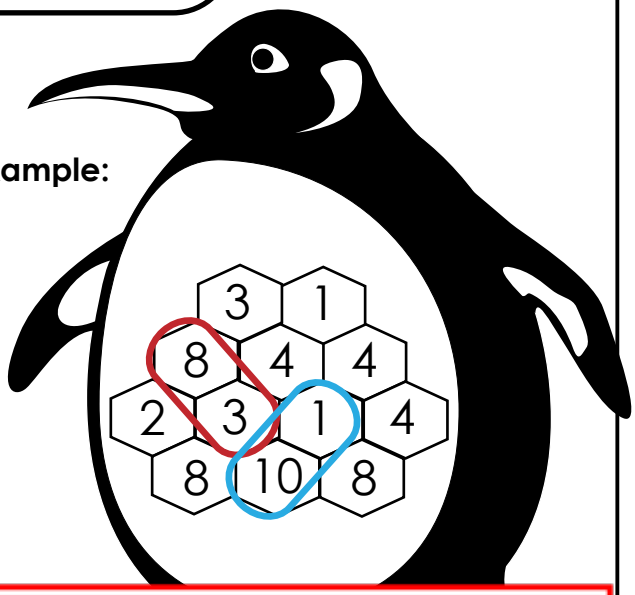

Number of Players

- 2 or 3

Material

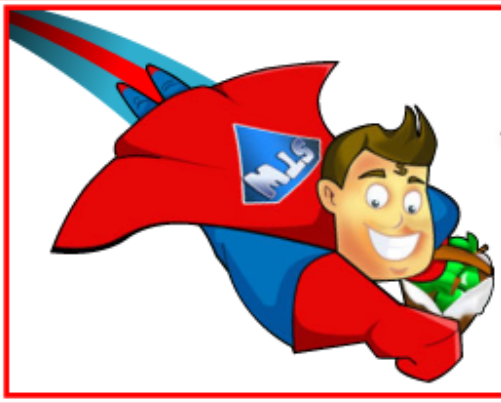

- Game board

~PREVIEW~

Please log in or register to download the printable version of this worksheet.

that have the numbers 8 and 3. Then player 2 may color joining shapes with the numbers 10 and 1.)

Management suggestions

- You may want to limit the amount of time a player is given to find a pair of numbers. (For example, if a player can't find a matching pair in 20 seconds, they lose their turn.)

Differentiation

- The last page of this file has a blank template so teachers or students can create their own custom version of the game.

Name(s): _____

Penguin Sum Game

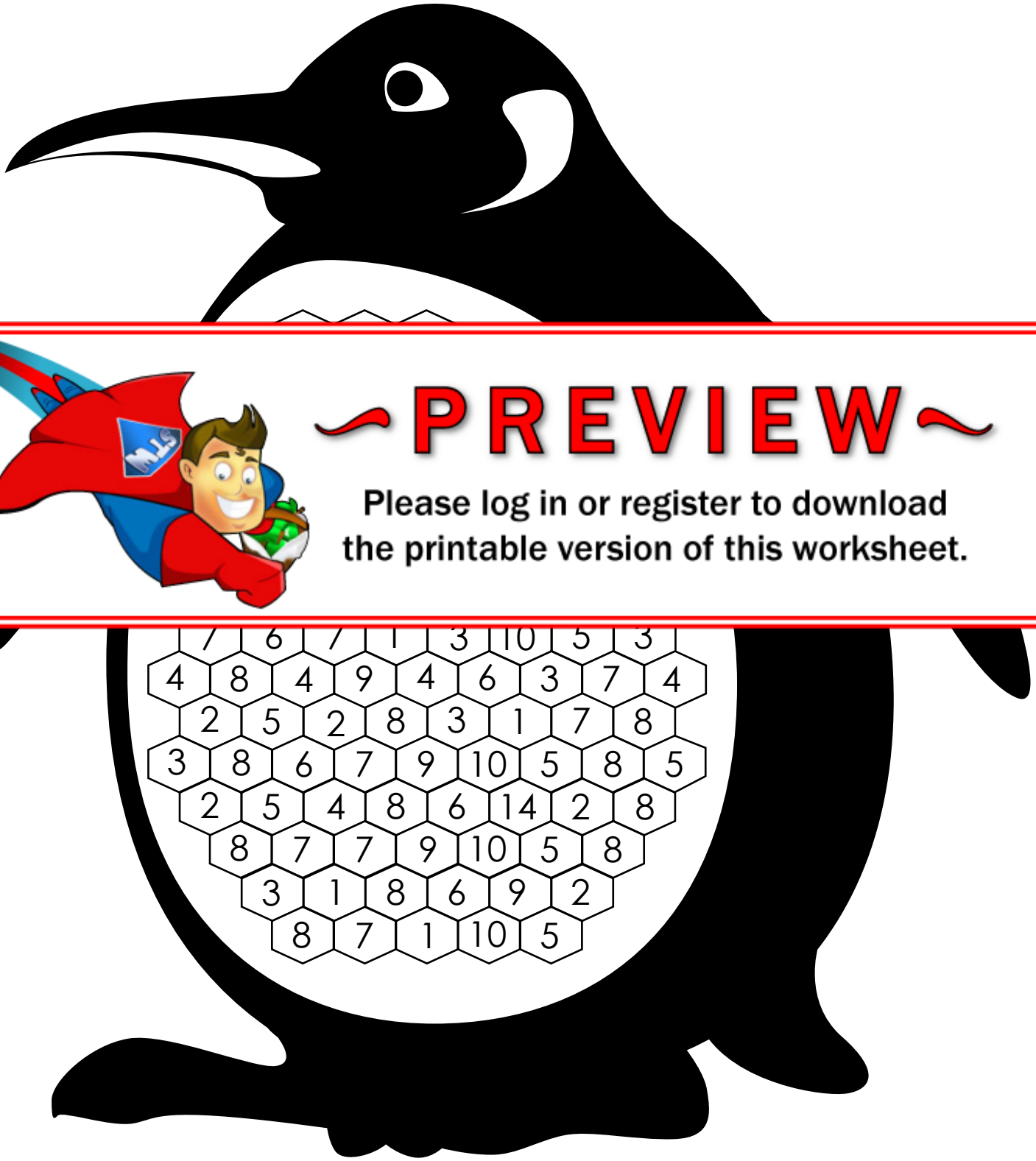

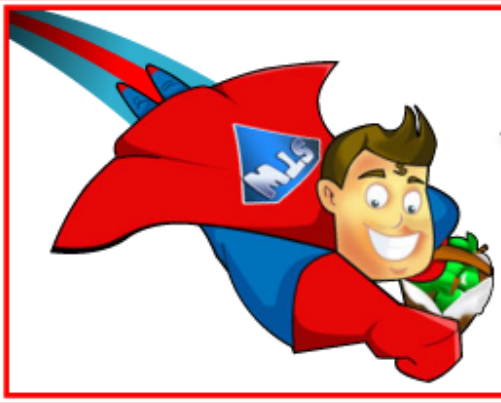

ⓐ

Find pairs of adjacent shapes that add up to 11.

~PREVIEW~

Please log in or register to download the printable version of this worksheet.

Name(s): _____

Penguin Sum Game

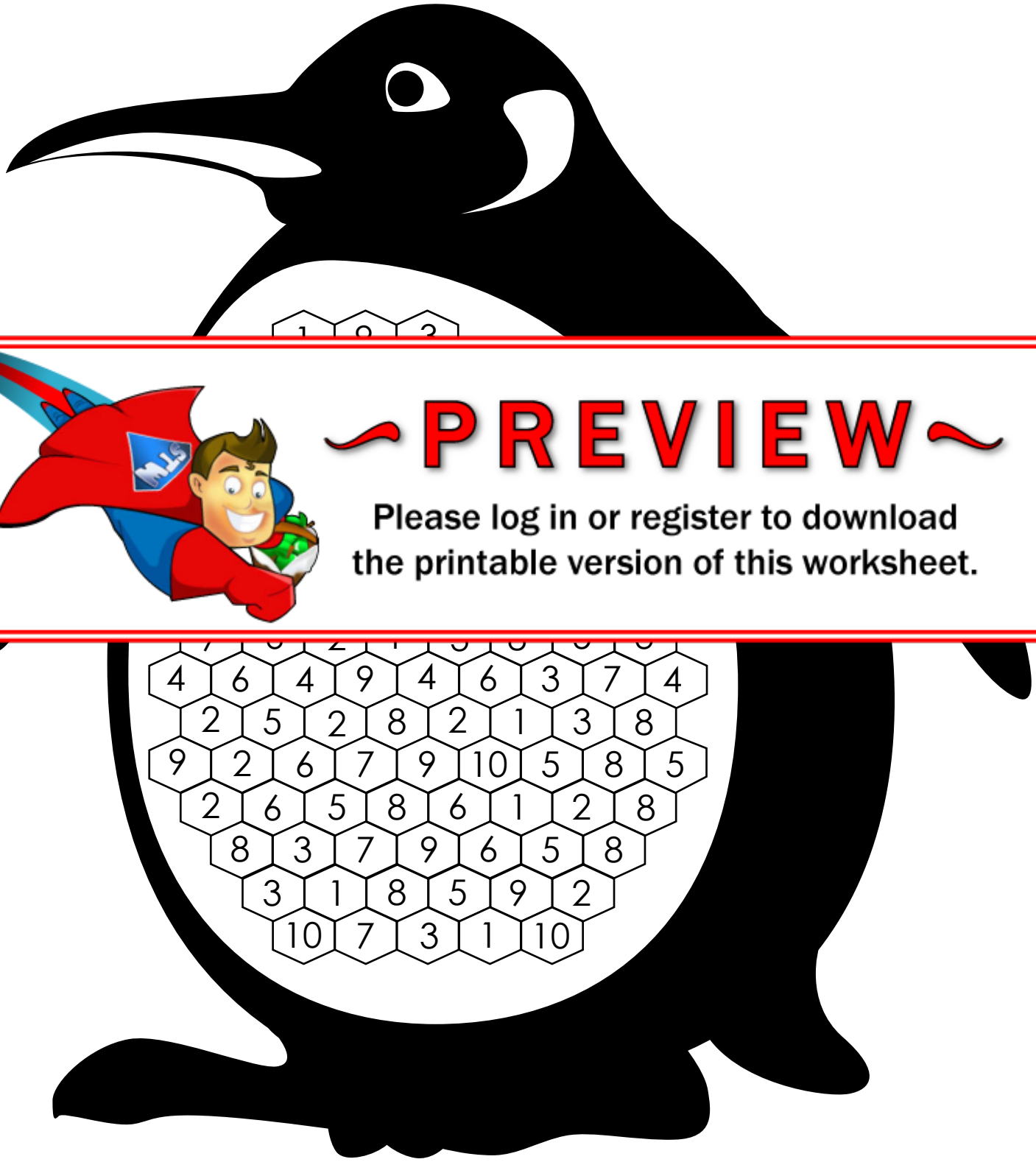

ⓑ

Find pairs of adjacent shapes that add up to 11.

~PREVIEW~

Please log in or register to download the printable version of this worksheet.

Name(s): _____

Penguin Sum Game

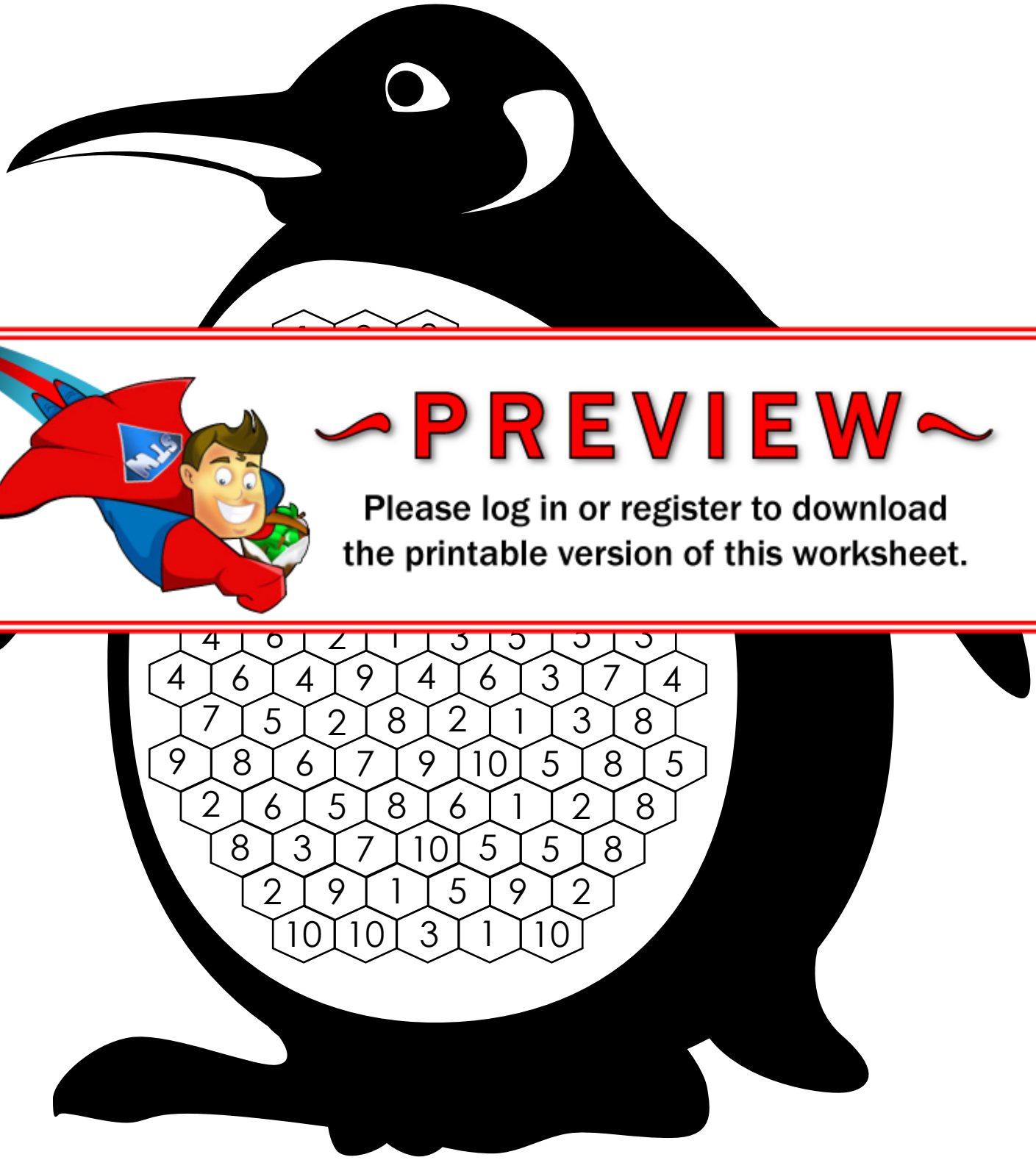

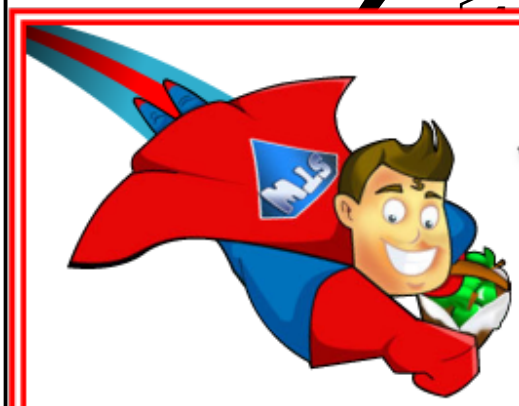

©

Find pairs of adjacent shapes that add up to 11.

~PREVIEW~

Please log in or register to download the printable version of this worksheet.

Name(s): _____

Penguin Sum Game

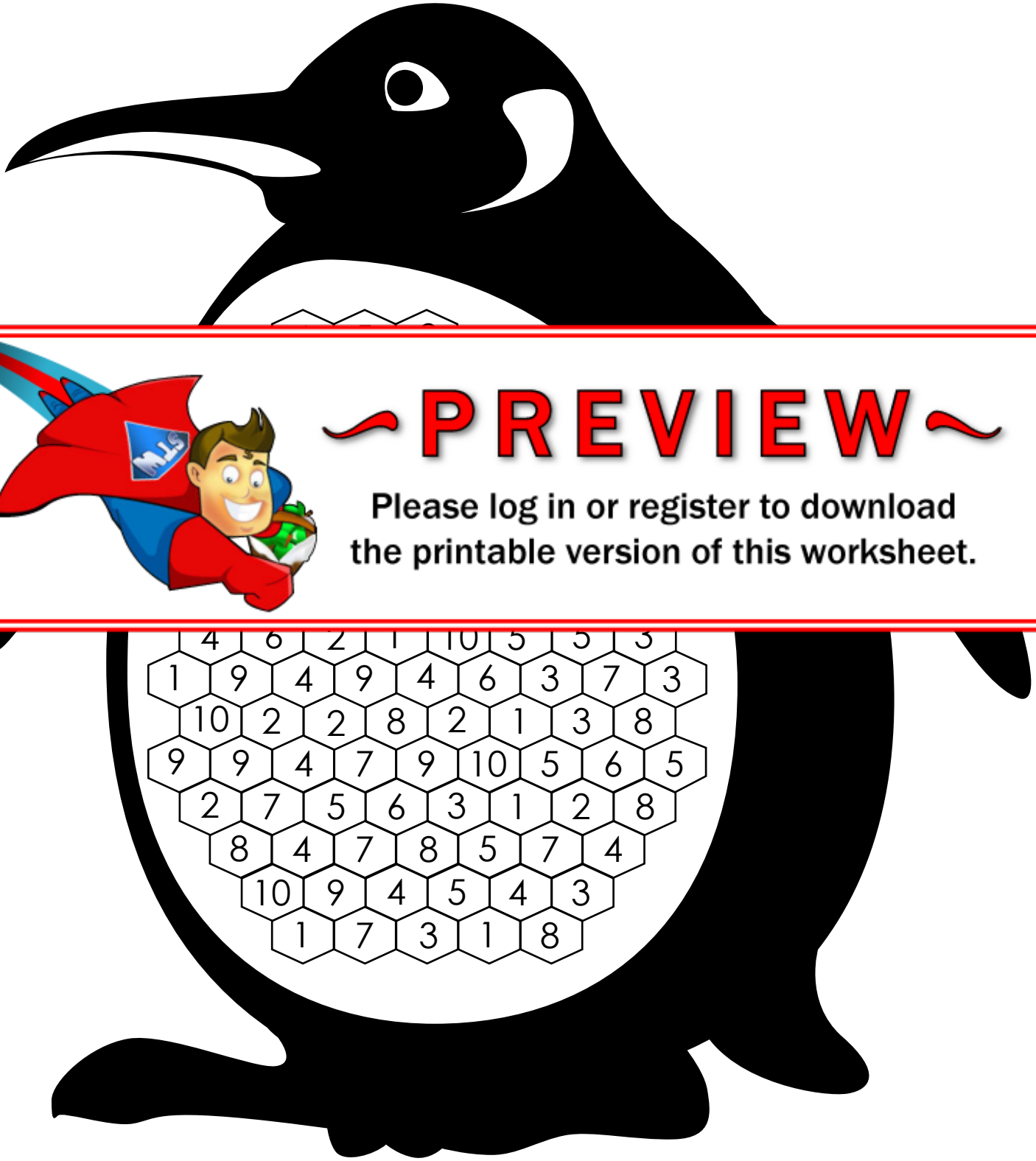

ⓓ

Find pairs of adjacent shapes that add up to 11.

~PREVIEW~

Please log in or register to download the printable version of this worksheet.

ANSWER KEY

Penguin Sum Game

a

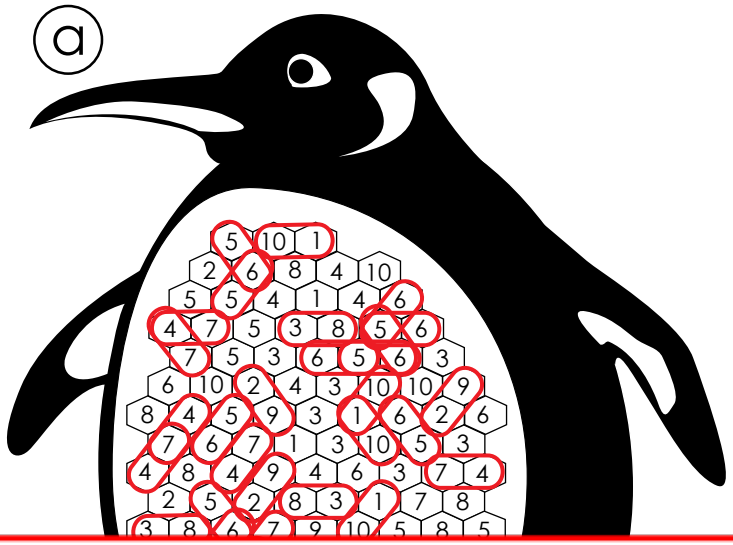

b

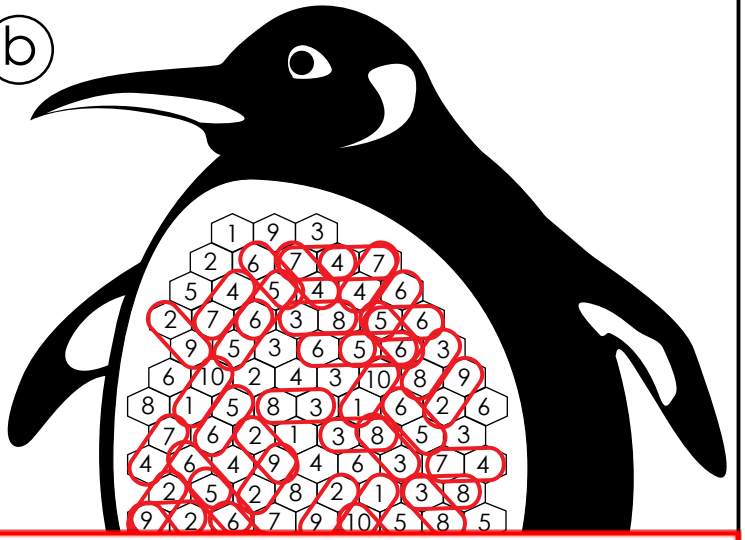

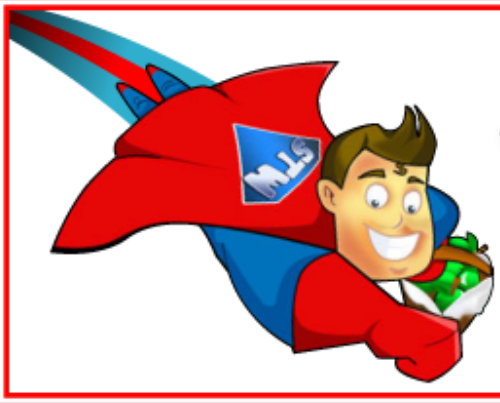

~PREVIEW~

Please log in or register to download the printable version of this worksheet.

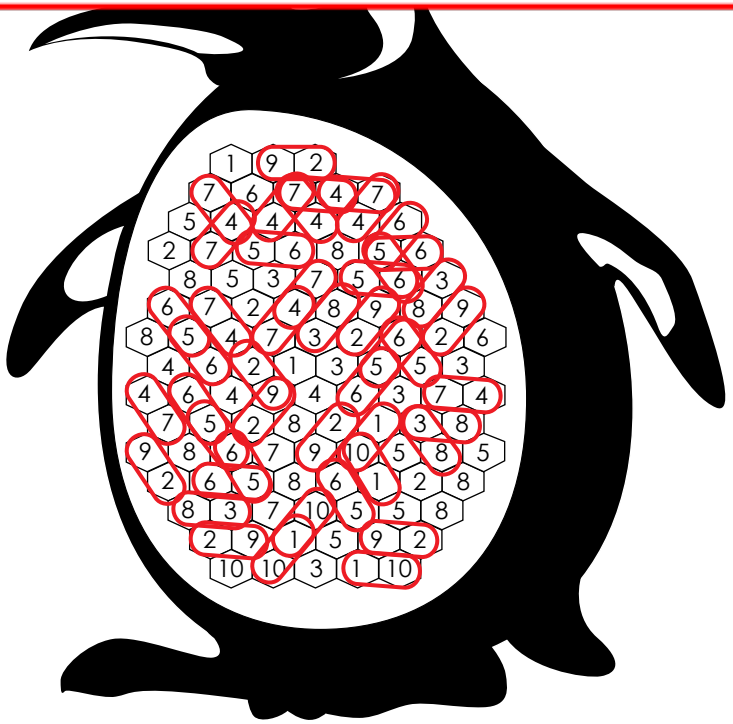

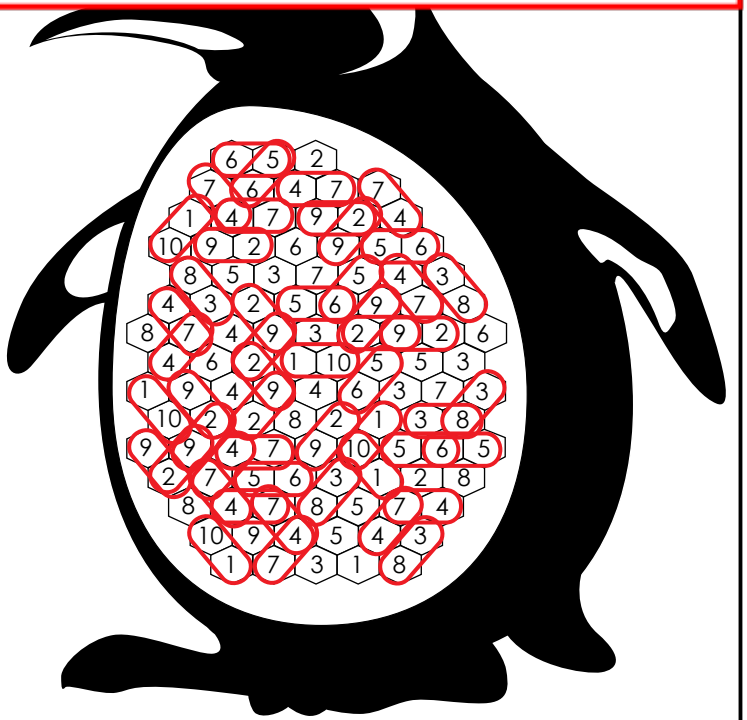

Name(s): _____

Penguin Sum Game

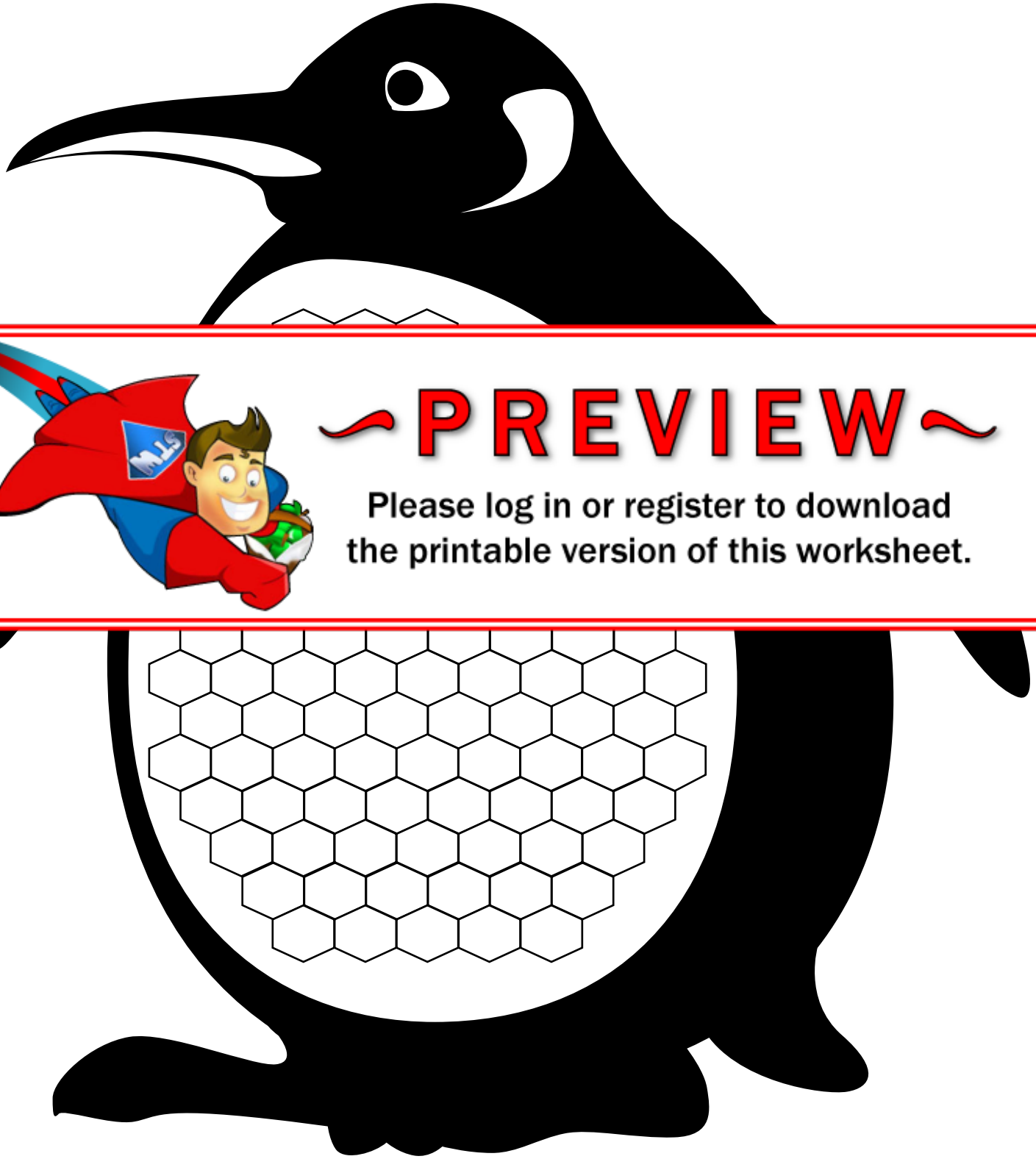

Find pairs of adjacent shapes that add up to 16.

~PREVIEW~

Please log in or register to download the printable version of this worksheet.