Name: _____

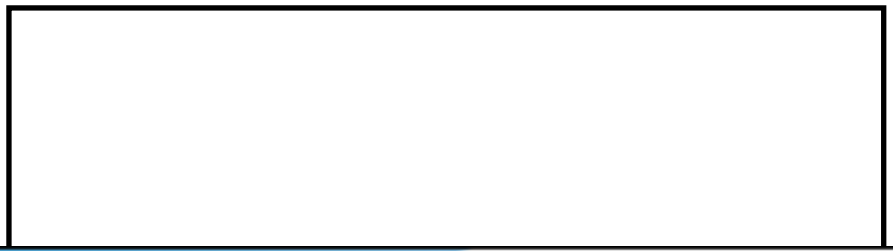

E-31

Daily Word Problem

Noah is replacing the tile floor in his kitchen. Each tile measures 1 foot by 1 foot and covers an area of 1 square foot.

Preview

Please log in to download the printable version of this worksheet.

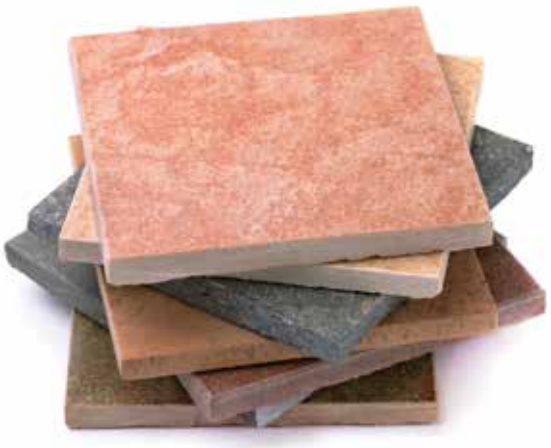

answer: _____

Name: _____

E-32

Daily Word Problem

Mona harvested strawberries from her farm. Last week she picked 2,459 strawberries. This week she picked 832 less than last week.

How many strawberries did she pick this week? _____

Preview

Please log in to download the printable version of this worksheet.

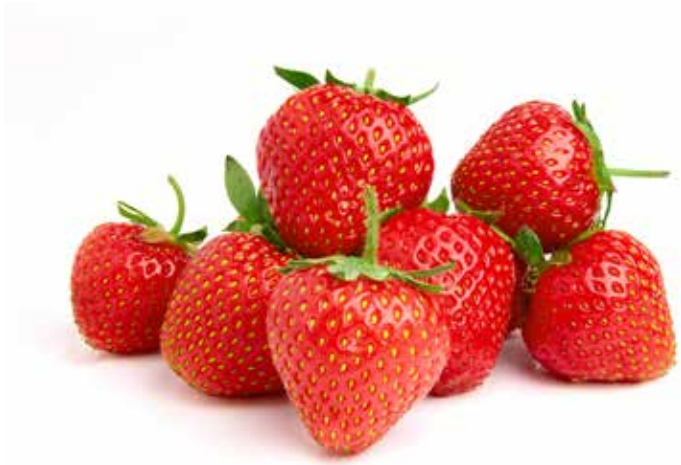

Name: _____

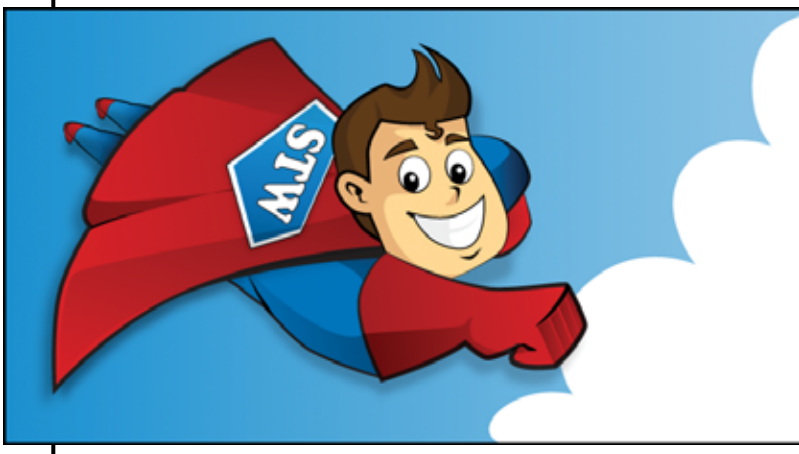

E-33

Daily Word Problem

In Woodbridge it snowed $\frac{2}{9}$ of an inch on Friday, $\frac{4}{9}$ of an inch on Saturday, and $\frac{5}{9}$ of an inch on Sunday.

How much more did it snow on Sunday than on Friday? _____

What is the total amount of

Preview

Please log in to download the printable version of this worksheet.

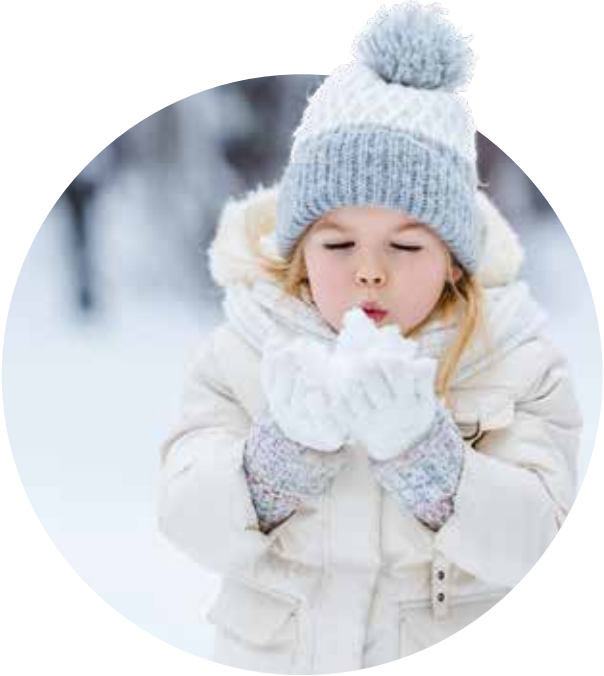

Name: _____

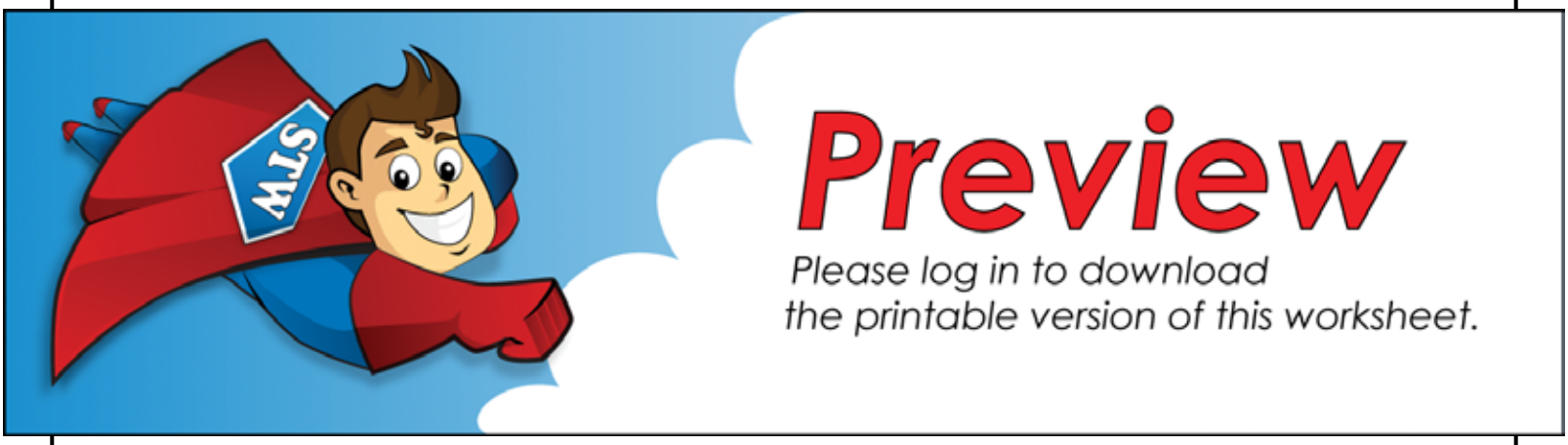

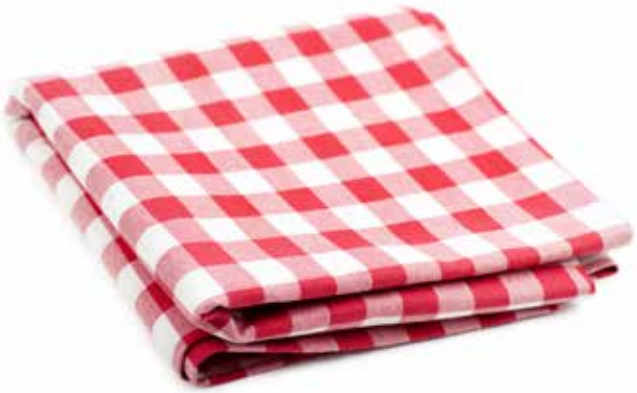

E-34

Daily Word Problem

Chloe bought a piece of fabric that was 8.73 meters long. She cut a length of 2.52 meters off to make a tablecloth. How many meters long is the piece of fabric she has left?

Show your work.

answer: _____

Name: _____

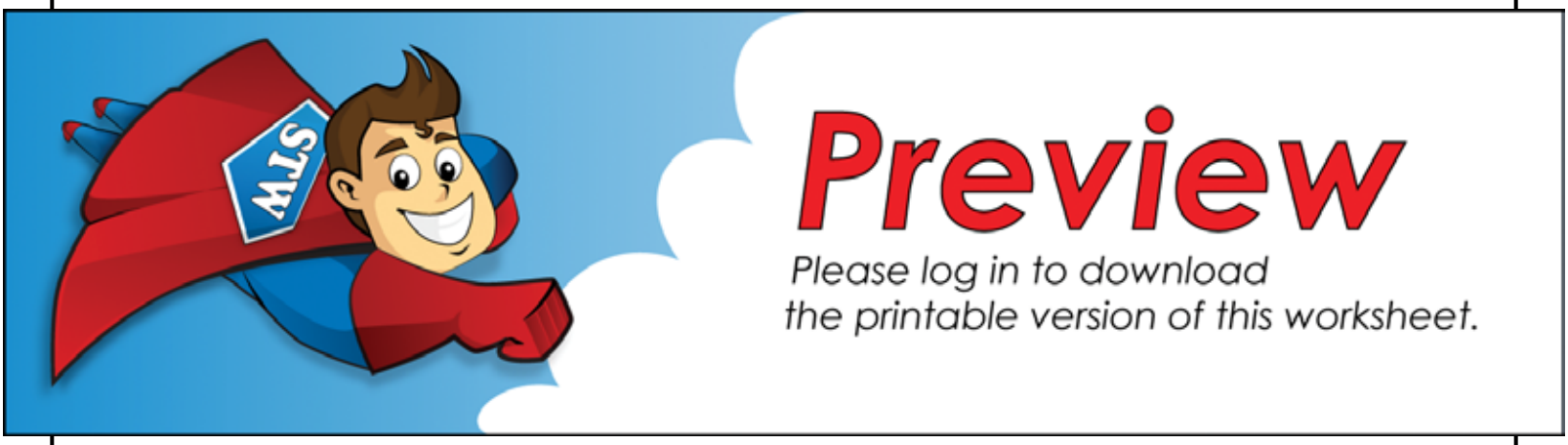

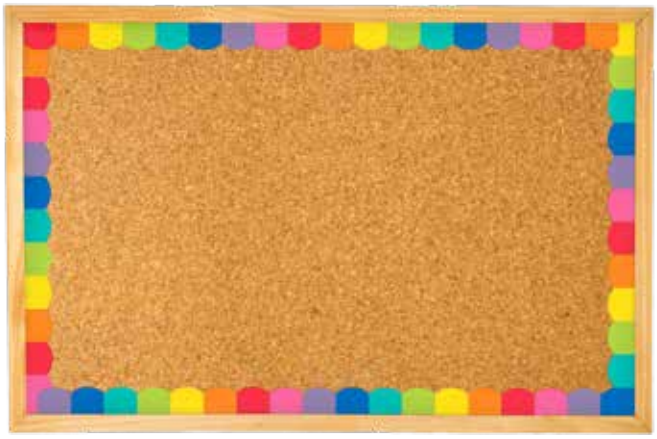

E-35

Daily Word Problem

Ms. Lopez is creating a border for a bulletin board in her classroom. The bulletin board measures 64.5 inches long and 32.5 inches wide. What is the perimeter, in inches, of the bulletin board?

Show your work.

answer: _____

E-31 through E-35 ANSWERS

Daily Word Problem

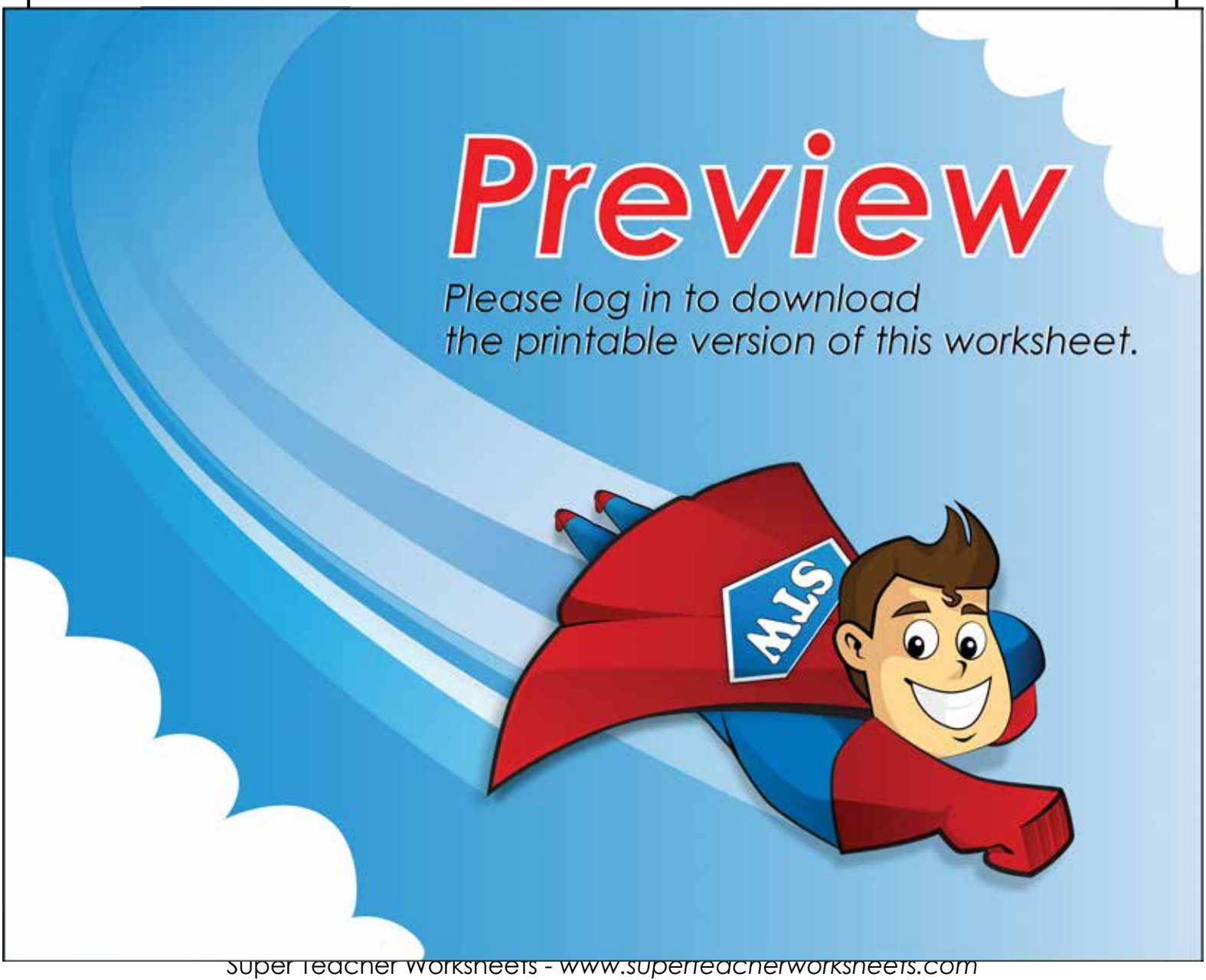