Name: _____

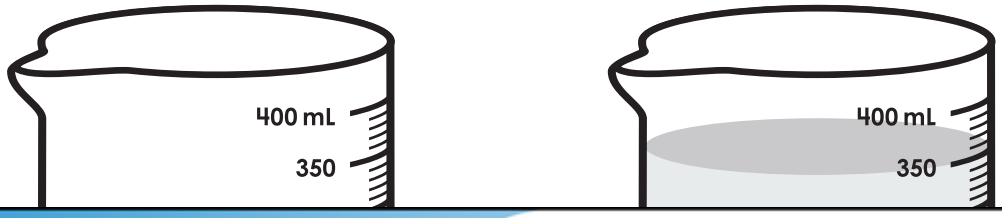

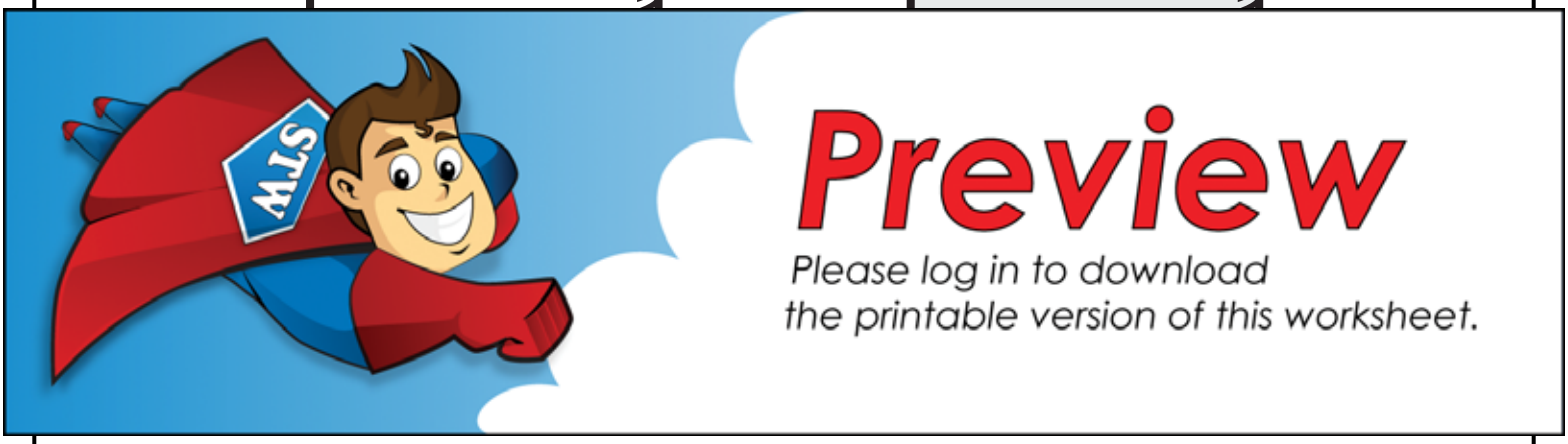

C-51 Addition, Subtraction, & Measurement **Single-Step**

Daily Word Problem

How much more liquid is in Beaker B than Beaker A?

Show your work.

answer: _____

Name: _____

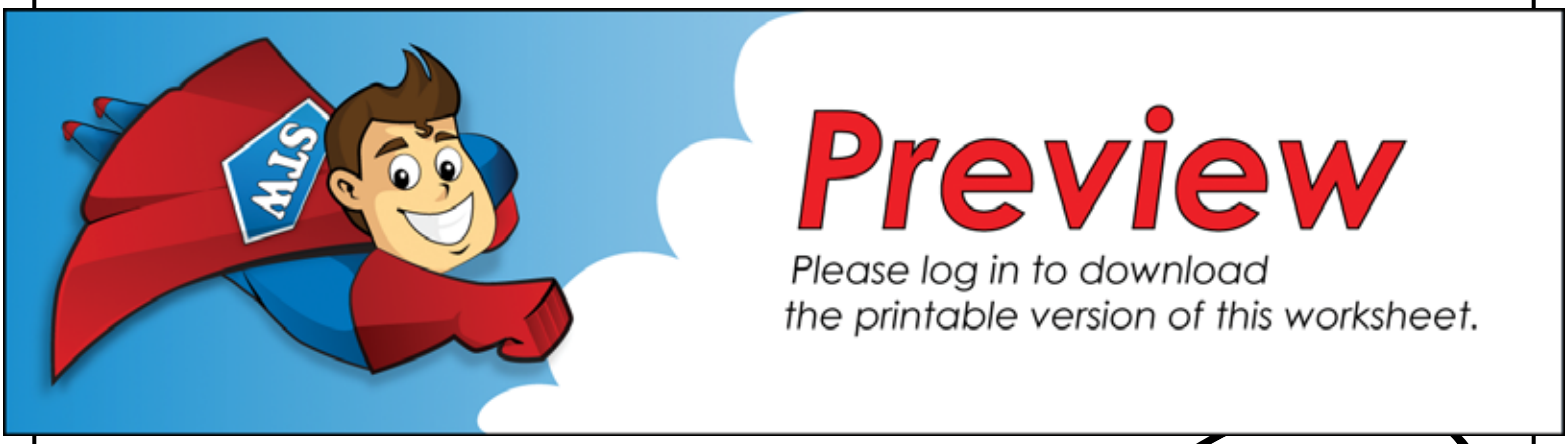

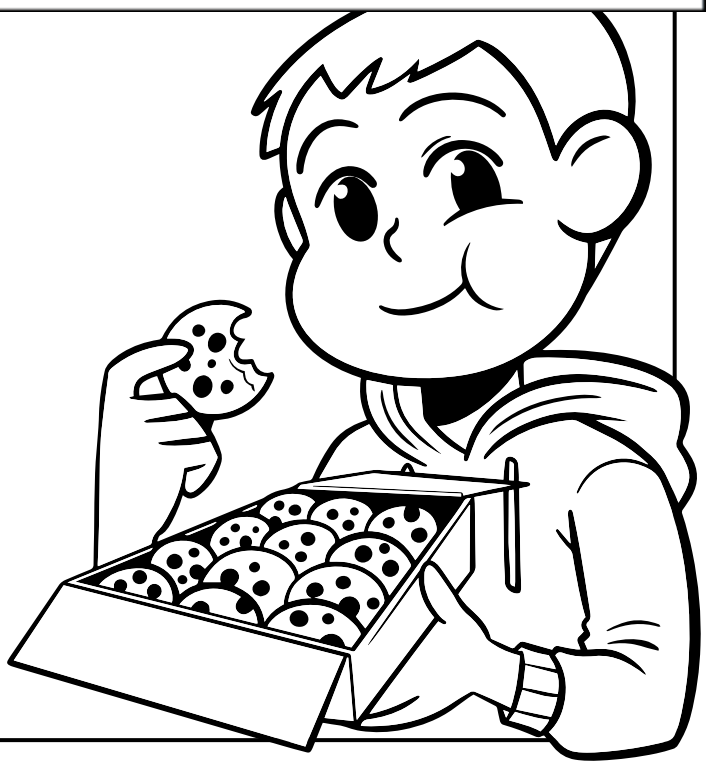

C-52 Operations Multi-Step

Daily Word Problem

Yesterday, Henry bought 3 boxes of 10 cookies. He ate some of the cookies last night. Today, he has 23 cookies left. How many cookies did he eat?

Show your work.

answer: _____

Name: _____

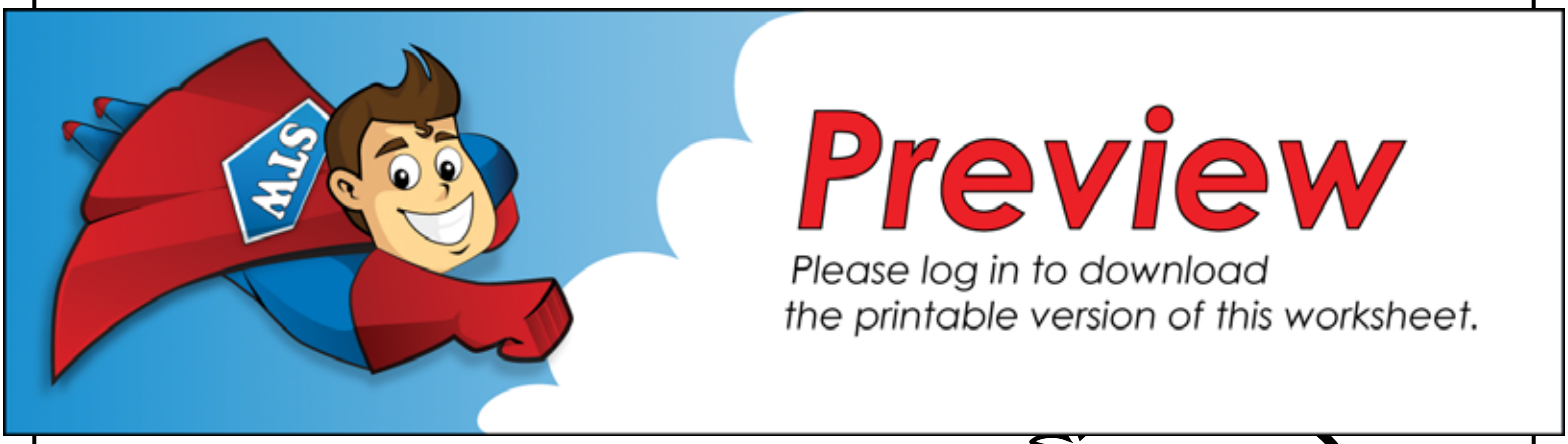

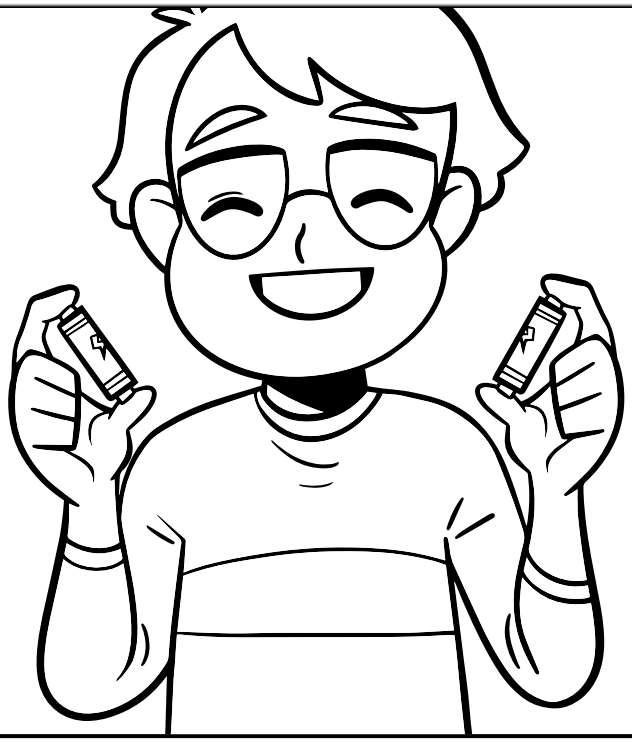

C-53 Basic Multiplication & Division **Single-Step**

Daily Word Problem

Malakai bought 9 packs of AA batteries. Each pack has 8 batteries in it. How many batteries did he buy altogether?

Show your work.

answer: _____

Name: _____

C-54 Basic Multiplication & Division **Single-Step**

Daily Word Problem

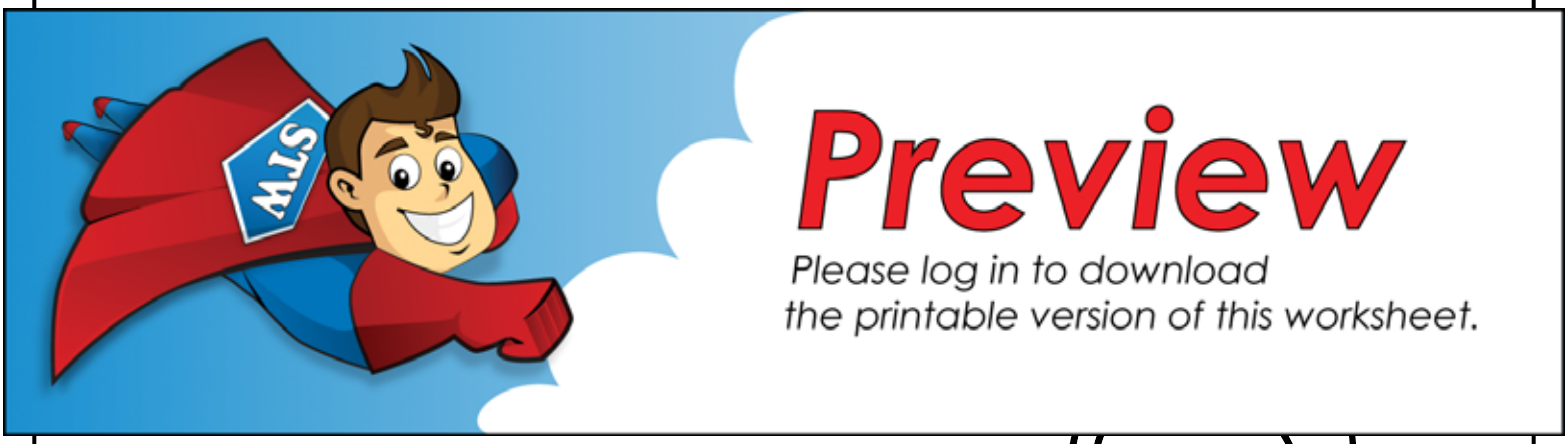

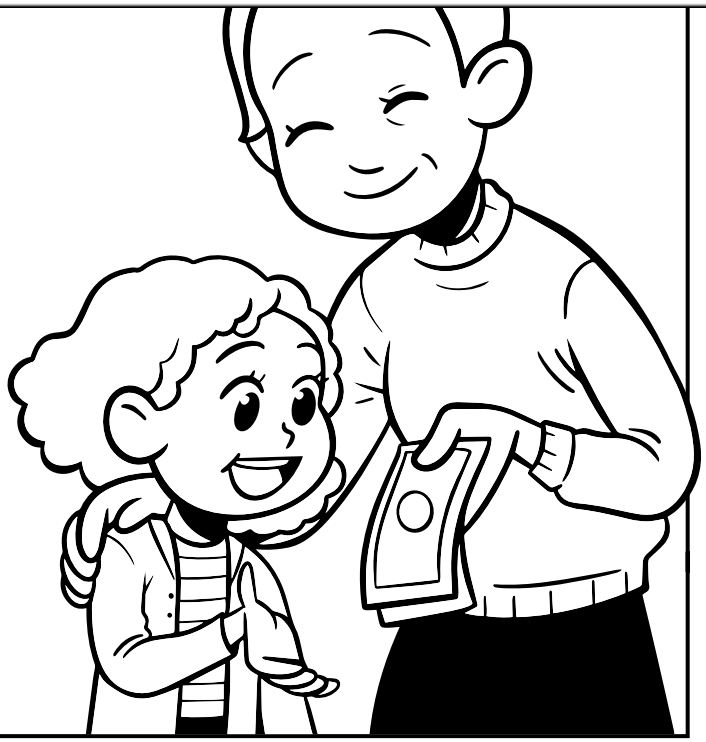

Grandma gives $20 to her four grandchildren. She tells them to divide the money equally among themselves. How much money does each child receive?

Show your work.

answer: _____

Name: _____

C-55 Operations **Multi-Step**

Daily Word Problem

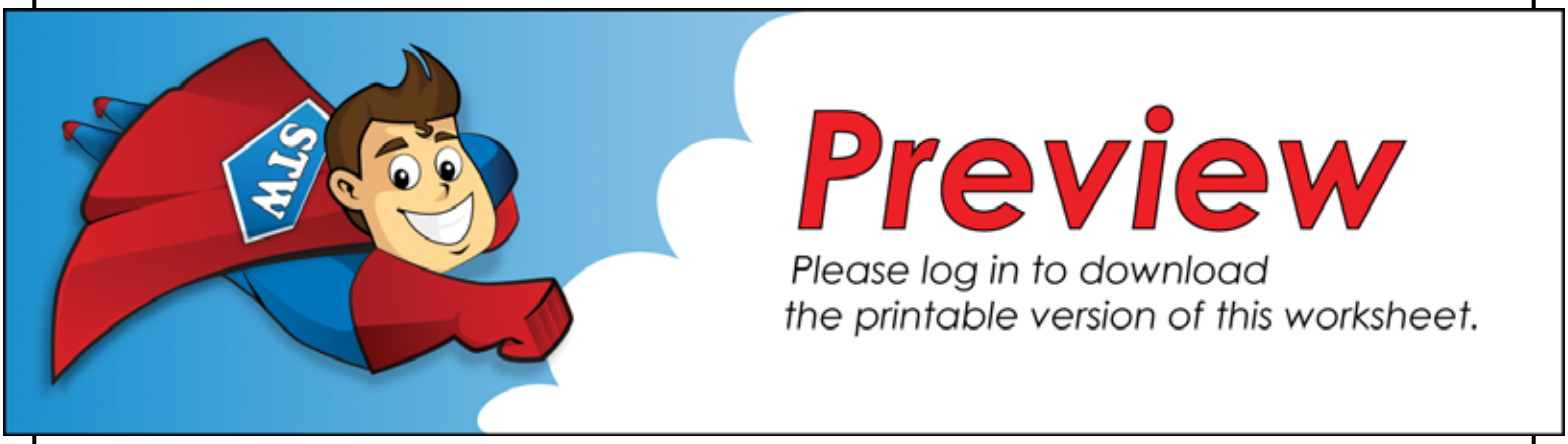

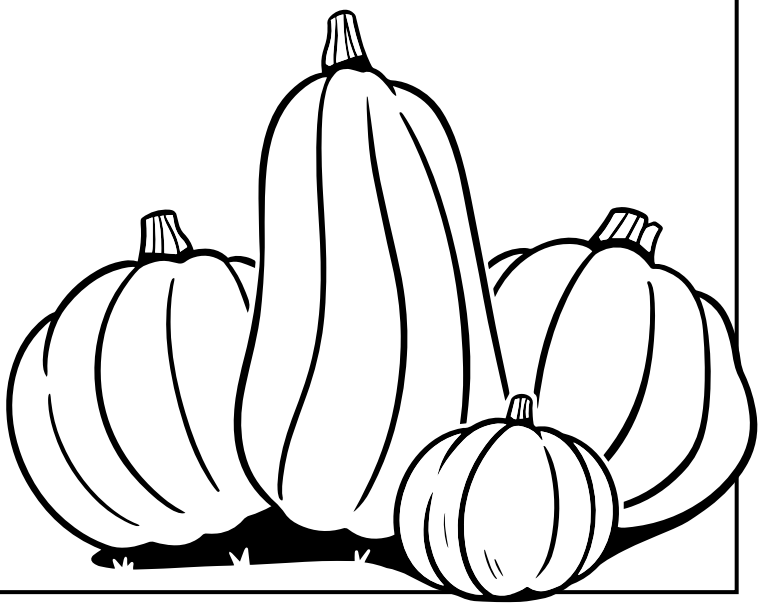

There are 16 pumpkins in a pumpkin patch. Half of them are yellow. One is green. The rest are orange. How many orange pumpkins are there?

Show your work.

answer: _____

C-51 through C-55 ANSWERS

Daily Word Problem

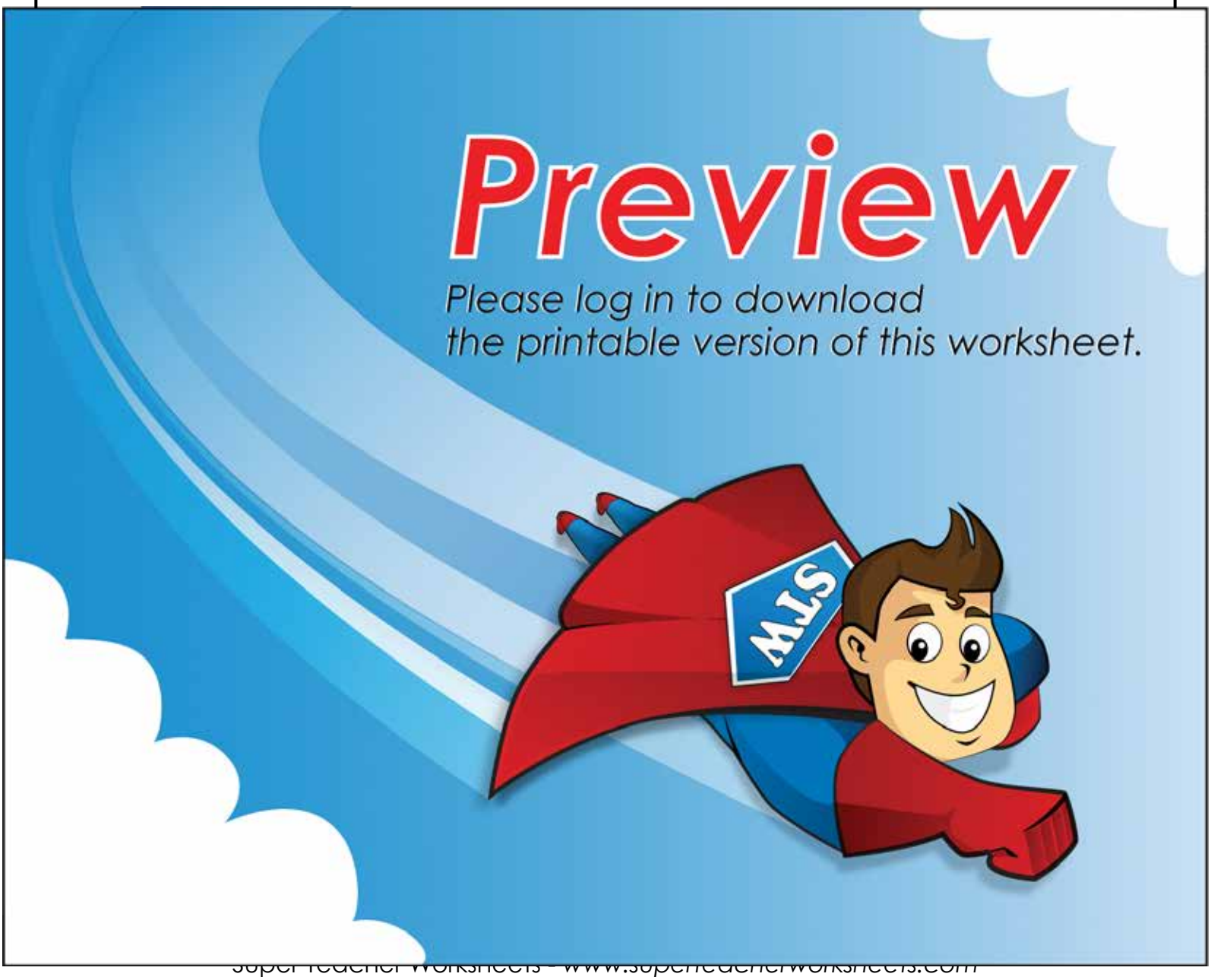