Name: _____

Daily Math Practice

B

086

Math Buzz

Complete the table.

In	15	9	23
Out	22		

Rule: Add 7

Subtract.

$$\begin{array}{r} 92 \\ -\ 58 \\ \hline \end{array} \qquad \begin{array}{r} 29 \\ -\ \ 7 \\ \hline \end{array}$$

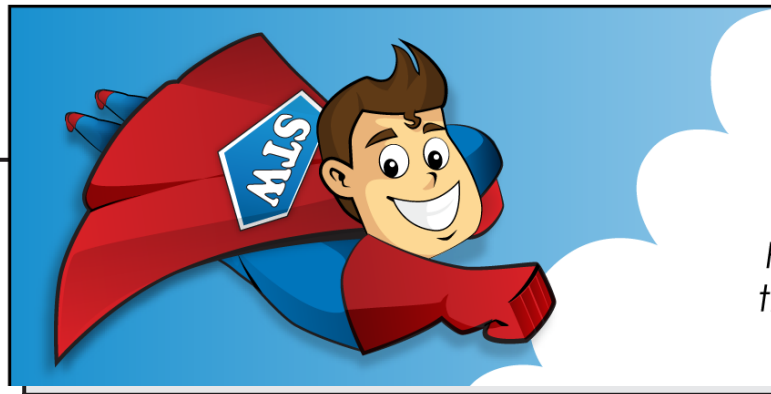

Count back by ones.

Preview

Please log in to download the printable version of this worksheet.

hotel. How many miles did they drive in all?

Show your work

answer: _____ **miles**

Name: _____

Daily Math Practice

B

087

Math Buzz

Complete the table.

In	Out
19	
12	4
30	

Write each number in expanded form.

206 _____

63 _____

142 _____

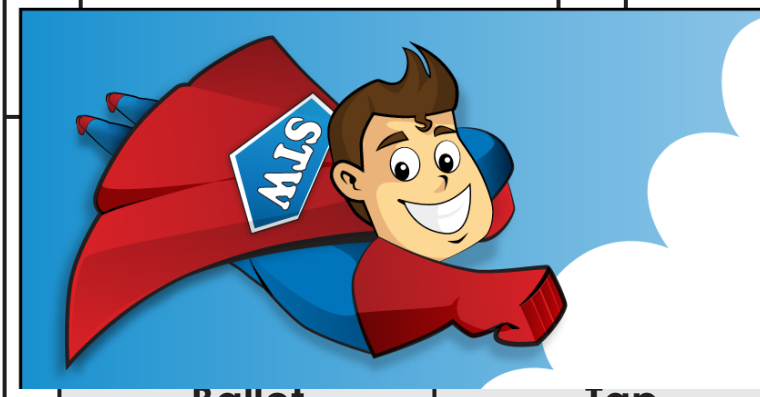

Which is the best estimate for the length of a pencil?

Preview

Please log in to download the printable version of this worksheet.

Ballet	Tap	Hip Hop
3:05	4:35	5:50
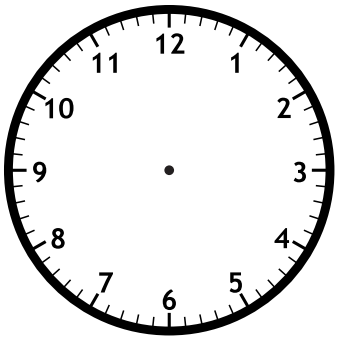	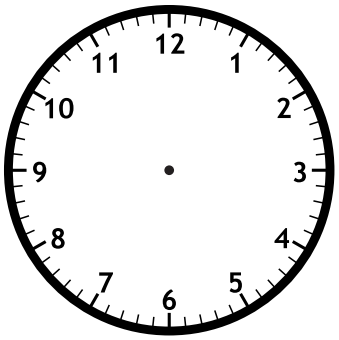	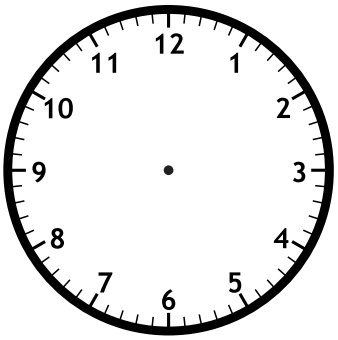

$$\begin{array}{r} 76 \\ +\ 8 \\ \hline \end{array}$$

$$\begin{array}{r} 64 \\ +\ 23 \\ \hline \end{array}$$

Name: _____

Daily Math Practice

B

088

Math Buzz

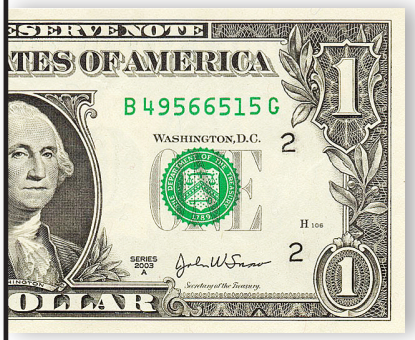

Find the total value of the money shown.

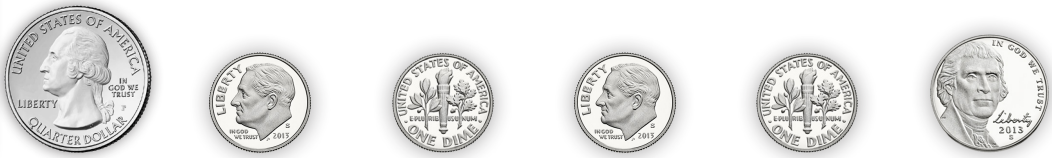

_____ _____ _____ _____ _____ _____ _____

answer: _____

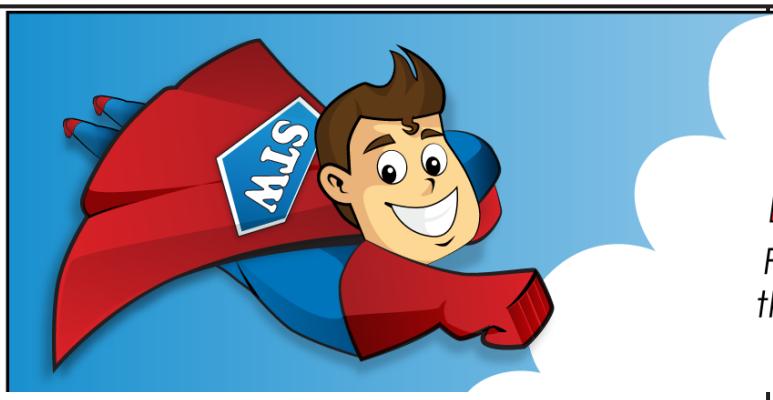

Preview

Please log in to download the printable version of this worksheet.

Casey built a garden bed in her backyard. She separated the garden into 4 columns and 2 rows. How many sections did Casey make in her garden?

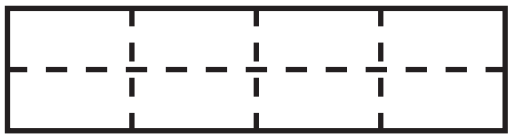

answer: _____ **sections**

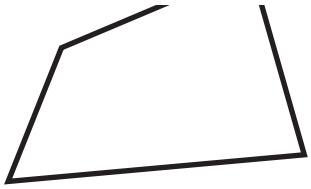

angles: _____

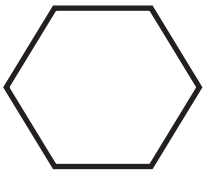

angles: _____

Fill in the value of the underlined digits.

7<u>8</u> _____ **<u>6</u>53** _____

Name: _____

Daily Math Practice

B

089

Math Buzz

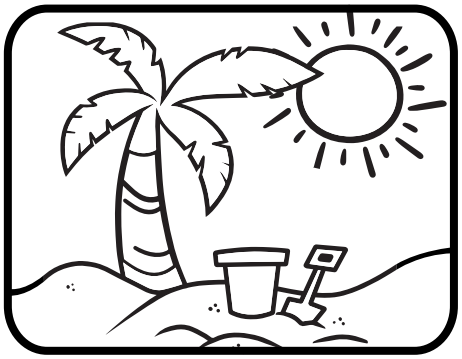

Choose the temperature that best matches the picture.

°F °F

20°F 80°F

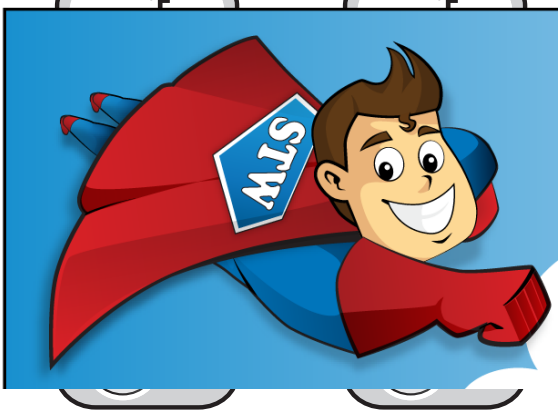

Add.

41 + 5 = _____

_____ = 59 + 32

13 + 40 = _____

Preview

Please log in to download the printable version of this worksheet.

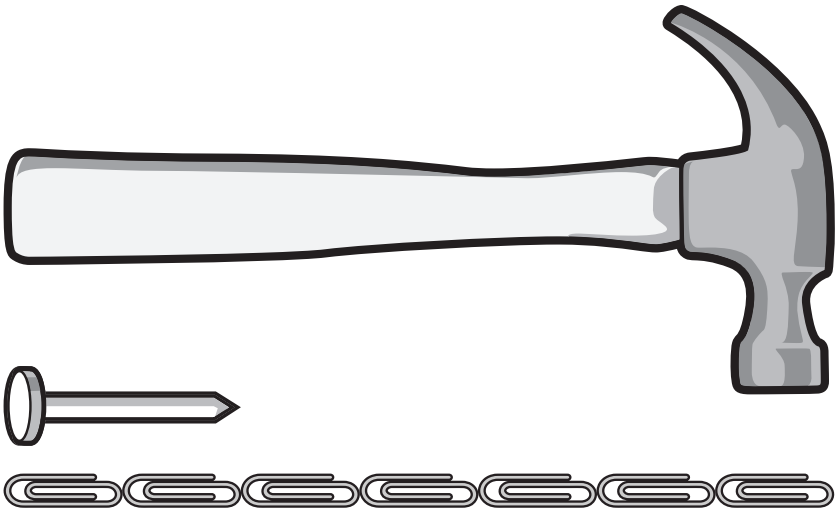

How many paperclips longer is the hammer than the nail?

answer: _____ **paperclips**

Belen had a box of 175 programs to pass out opening night of the play. She passed out 10 right away. How many programs does she have left to pass out?

answer: _____ **programs**

Name: _____

Daily Math Practice

B

090

Math Buzz

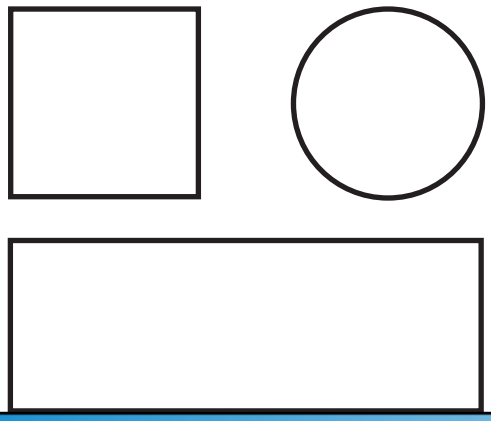

Draw lines to divide each shape into halves. Shade one half of each shape.

Principal Todoro ordered school spirit shirts. They came in two boxes. One box had 240 youth shirts. The other box had 100 adult shirts. How many shirts did she order in all?

answer: _____ **shirts**

Solve.

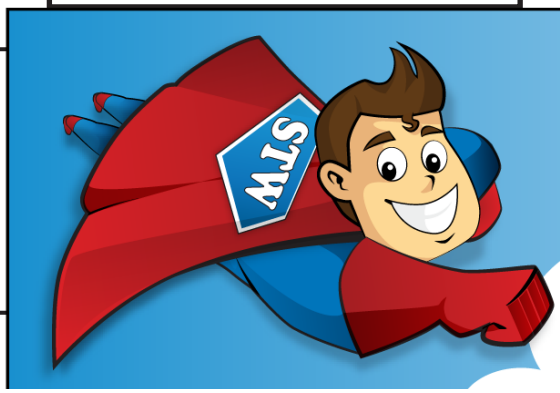

Find the difference

Preview

Please log in to download the printable version of this worksheet.

shows how many snowballs she and her friends made.

Snowballs Made	
Ebelin	
Darrel	
Hector	
Bianca	

Each ◯ = 1 snowball

Who made the least amount of snowballs?

_____

Which two friends made the same number of snowballs?

_____

How many snowballs did they make in all?

_____

Math Buzz ANSWERS

Daily Math Practice
B
086-090

Complete the table.

In	15	9	23
Out	22	16	30

Rule: Add 7

Subtract.

$$\begin{array}{r} \overset{8}{\cancel{9}}\overset{12}{2} \\ -\ 58 \\ \hline 34 \end{array} \qquad \begin{array}{r} 29 \\ -\ 7 \\ \hline 22 \end{array}$$

Count back by ones.

803, 802, 801, 800,

799, 798, 797, 796

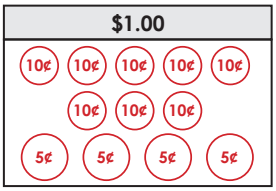

Draw coins to make $1.00 using **only dimes and nickels.**

answers may vary

The Langmore family drove 57 miles to get to Fun World Amusement Park. Then they drove 16 miles to get to their hotel. How many miles did they drive in all?

Show your work

57 + 16 = 73

answer: 73 miles

Complete the table.

In	Out
19	11
12	4
30	22

Write each number in expanded form.

206 200 + 6

63 60 + 3

142 100 + 40 + 2

Which is the best estimate for the length of a pencil?

7 feet 7 inches

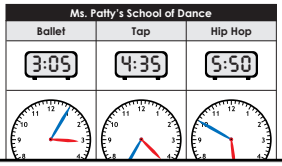

Draw hands on each clock to show what time Ms. Patty's dance classes start.

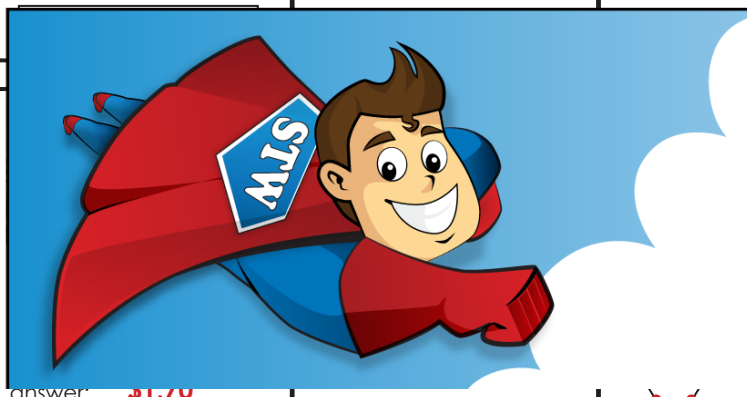

Add.

$$\begin{array}{r} 24 \\ +\ 10 \\ \hline 34 \end{array} \qquad \begin{array}{r} \overset{1}{7}6 \\ +\ 8 \\ \hline 84 \end{array} \qquad \begin{array}{r} 64 \\ +\ 23 \\ \hline 87 \end{array}$$

Preview

Please log in to download the printable version of this worksheet.

answer: $1.70

angles:

answer: sections

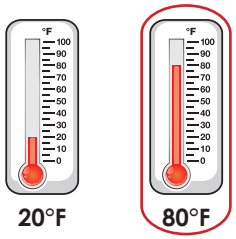

Choose the temperature that best matches the picture.

20°F 80°F

Add.

41 + 5 = 46

91 = 59 + 32

13 + 40 = 53

Write each number in word form.

89 eighty-nine

977 nine hundred seventy-seven

Belen had a box of 175 programs to pass out opening night of the play. She passed out 10 right away. How many programs does she have left to pass out?

175 − 10 = 165

answer: 165 programs

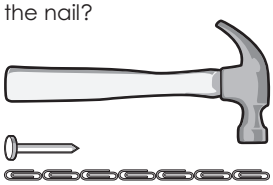

How many paperclips longer is the hammer than the nail?

answer: 5 paperclips

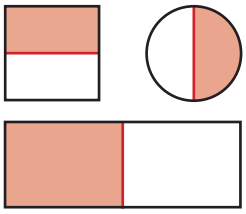

Draw lines to divide each shape into halves. Shade one half of each shape.

Principal Todoro ordered school spirit shirts. They came in two boxes. One box had 240 youth shirts. The other box had 100 adult shirts. How many shirts did she order in all?

240 + 100 = 340

answer: 340 shirts

Compare. Write >, <, =.

860 > 680

Solve.

Find the difference between 96 and 17.

79

Subtract 7 from 69.

62

Who made the least amount of snowballs?

Darrel

Which two friends made the same number of snowballs?

Ebelin & Bianca

How many snowballs did they make in all?

21