Name: _____

Count by 3s

Count by 3s and fill in the missing numbers in each group of penguins.

a.

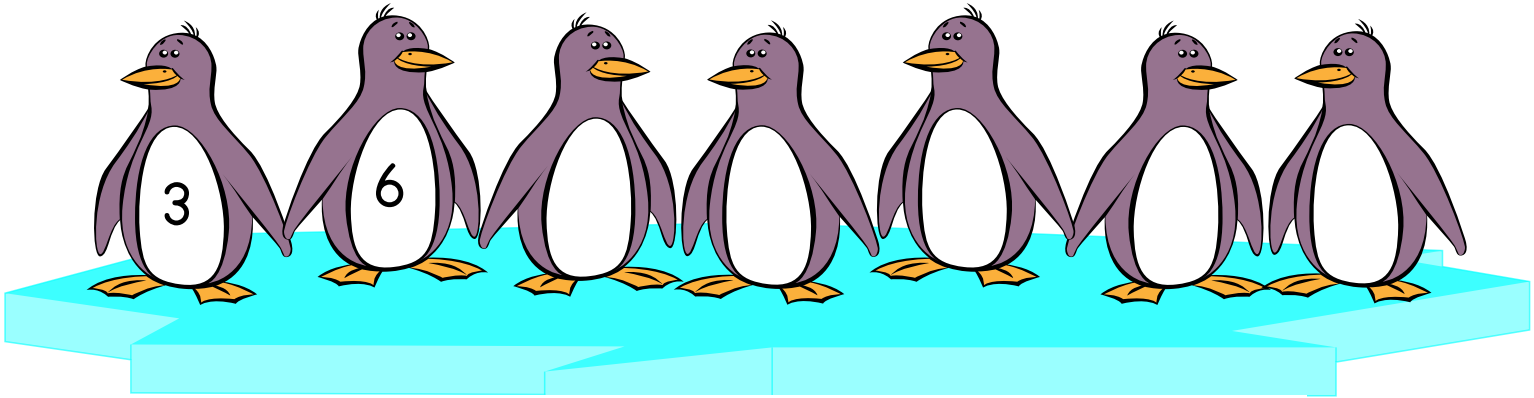

b.

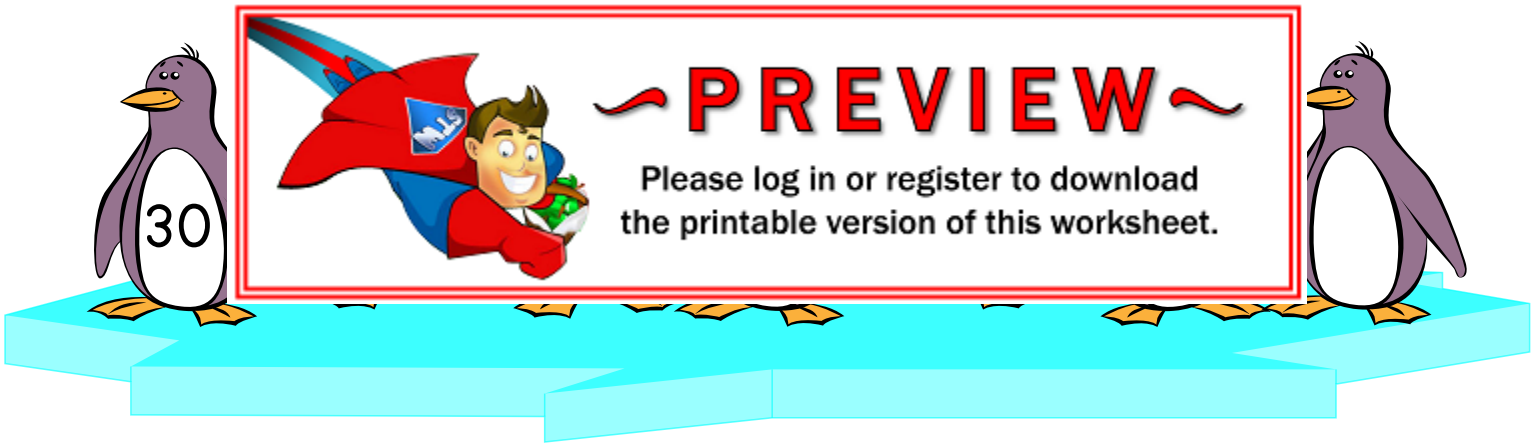

~PREVIEW~
Please log in or register to download the printable version of this worksheet.

c.

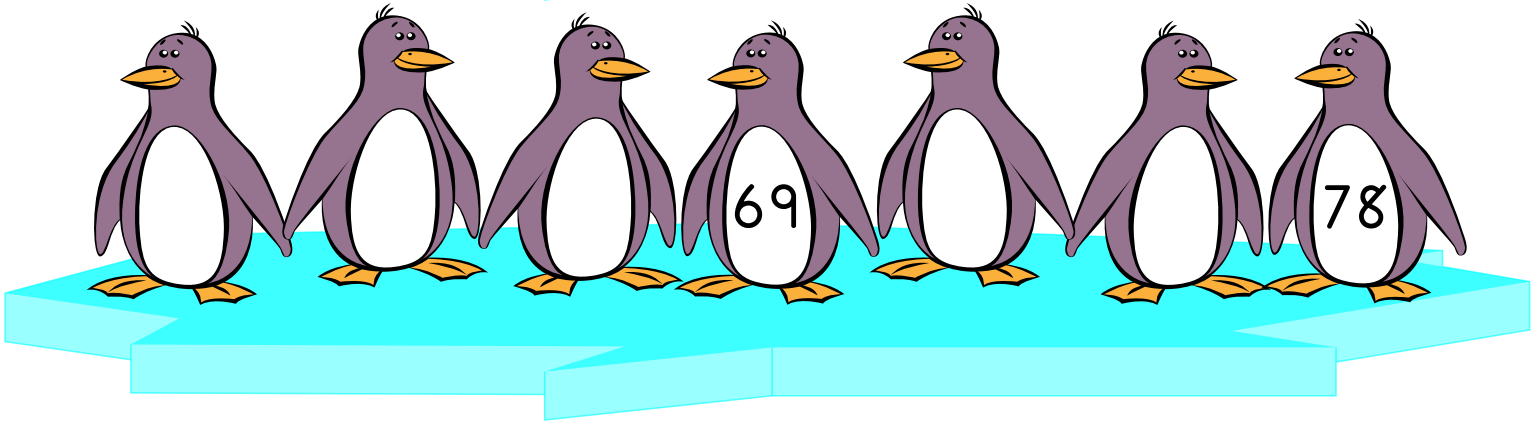

ANSWER KEY

Count by 3s

Fill in the missing numbers for each group of penguins by counting by 3.

a.

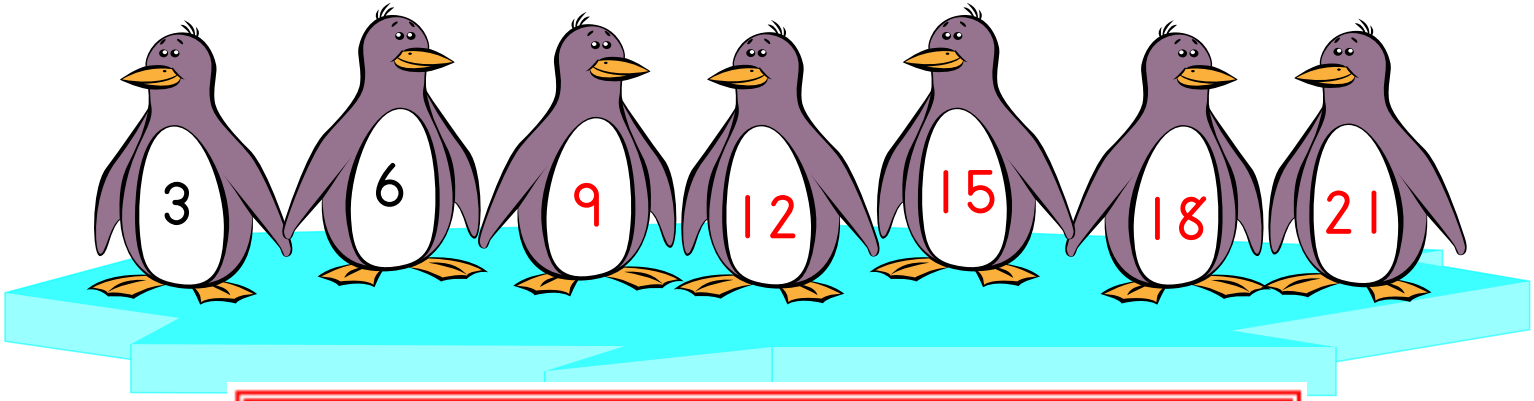

b.

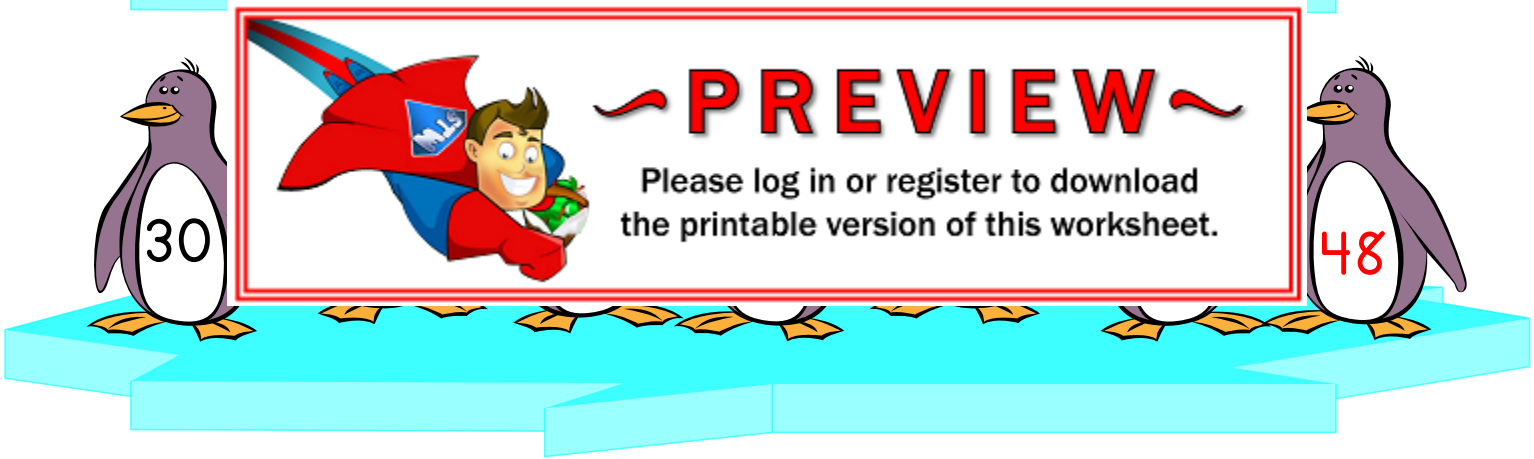

~PREVIEW~
Please log in or register to download the printable version of this worksheet.

c.

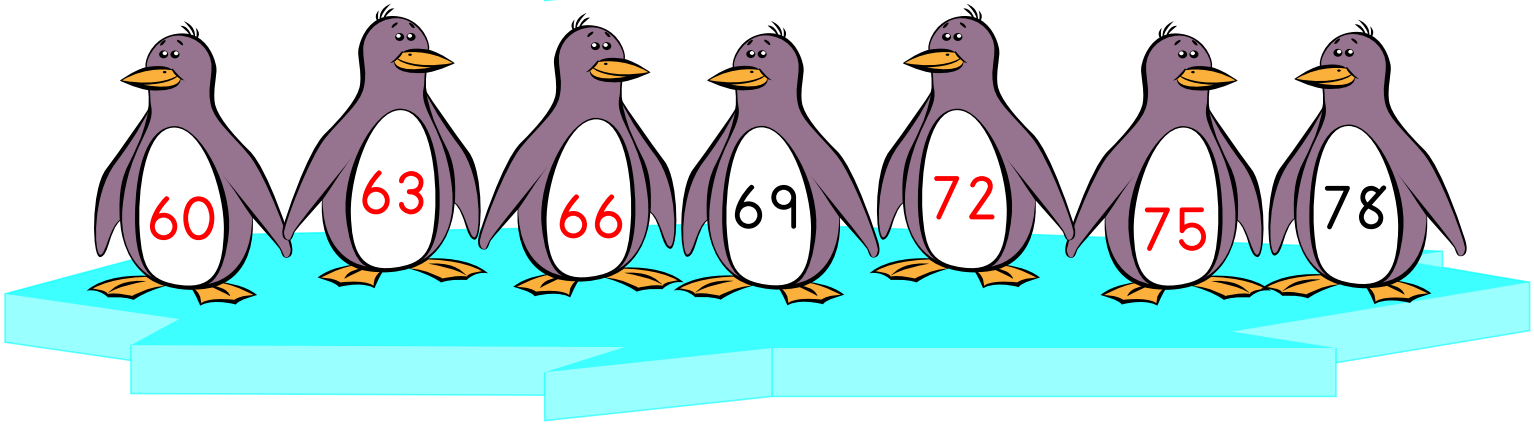